N12/3/GEOGR/SP2/ENG/TZ0/XX/Q

88125203

International Baccalaureate®
Baccalauréat International
Bachillerato Internacional

GEOGRAPHY
STANDARD LEVEL
PAPER 2

Thursday 8 November 2012 (morning)

1 hour 20 minutes

INSTRUCTIONS TO CANDIDATES

- Do not open this examination paper until instructed to do so.
- Answer two questions. Each question is worth *[20 marks]*.
- Each question must be selected from a different optional theme, A – G.
- Do not answer two questions on the same optional theme.
- Use case studies, examples, maps and/or diagrams where relevant.
- A copy of the Geography Paper 2 Resources Booklet is required for this paper.
- The maximum mark for this examination paper is *[40 marks]*.

© International Baccalaureate Organization 2012

*Answer **two** questions. Each question must be selected from a different optional theme. (Do not answer two questions on the same optional theme.)*

Wherever possible, answers should include case studies and examples, and where relevant, large, well drawn maps and diagrams.

Optional Theme A — Freshwater – issues and conflicts

1. (a) Describe **two** processes involved in the transport of a river's load. *[2+2]*

(b) Explain **two** environmental impacts of agriculture on water quality. *[3+3]*

(c) "Floodplain management strategies have more costs than benefits." Discuss this statement. *[10]*

2.

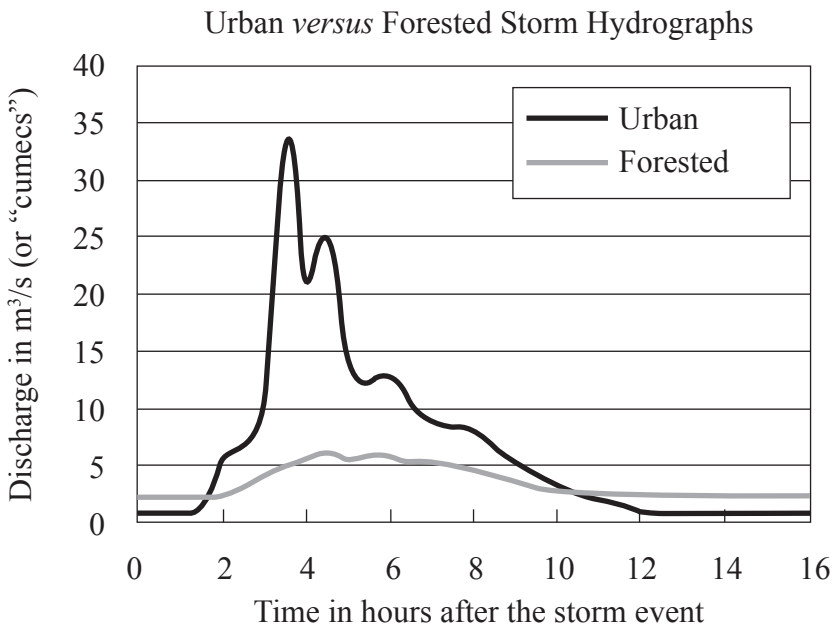

The diagram shows the response of a stream in an urban area compared with that of a stream in a neighbouring forested area after the same rainstorm event. (The basins are of similar size and drainage density.)

[Source: www.mdsg.umd.edu/images/uploads/siteimages/CQ/V07N2/urban_forest_hydrograph
Graph from Ken Belt, USDA Forest Service.]

(a) Describe **four** differences between the two hydrographs shown on the diagram. *[4]*

(b) Suggest reasons why the urban and forested hydrographs show different responses to the storm event. *[6]*

(c) With reference to a named river flood event, examine the relative importance of natural and human causes. *[10]*

Optional Theme B — Oceans and their coastal margins

3.

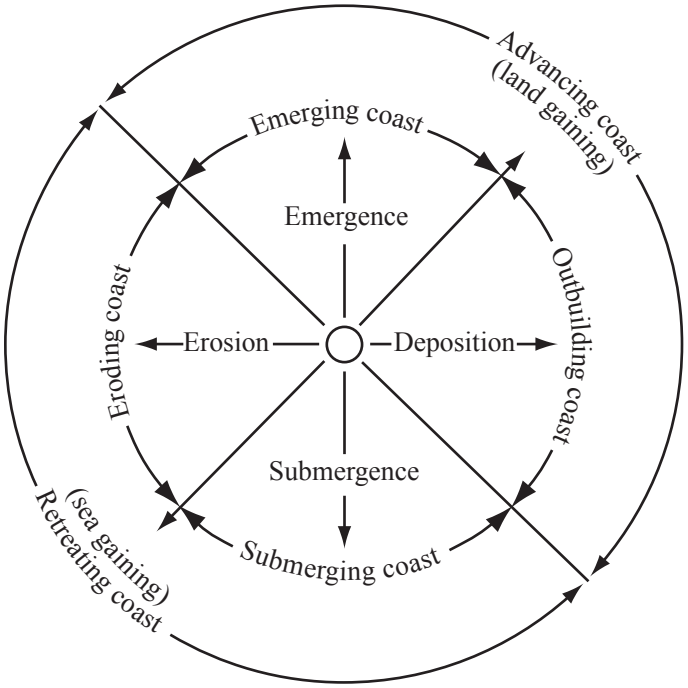

The diagram shows a model of coastal advance and retreat.

[Source: http://science.jrank.org/article_images/science.jrank.org/coasts-and-coastal-processes.1.jpg]

(a) Identify **two** reasons shown on the diagram why some coasts advance. *[2]*

(b) Explain why cliffs are often found along retreating coasts. *[3]*

(c) Explain the global distribution of ocean ridges. *[5]*

(d) Examine how the exploitation of **one** named oceanic resource has led to geopolitical conflict. *[10]*

4. (a) Outline **one** economic and **one** environmental benefit of coral reefs. *[2+2]*

(b) Explain the function of the oceanic conveyor belt(s). *[6]*

(c) Examine the economic effects of El Niño and/or La Niña events. *[10]*

Optional Theme C — Extreme environments

5. *If you choose to answer this question refer to the map on page 2 in the Resources Booklet.*

The map shows different levels of aridity in Africa and the areas at most risk from climate change.

(a) *[2+2]*

Questions removed for copyright reasons

(b) *[6]*

(c) Examine the importance of water in the development of the landforms in any **one** extreme environment (glacial, periglacial, or hot, arid). *[10]*

6.

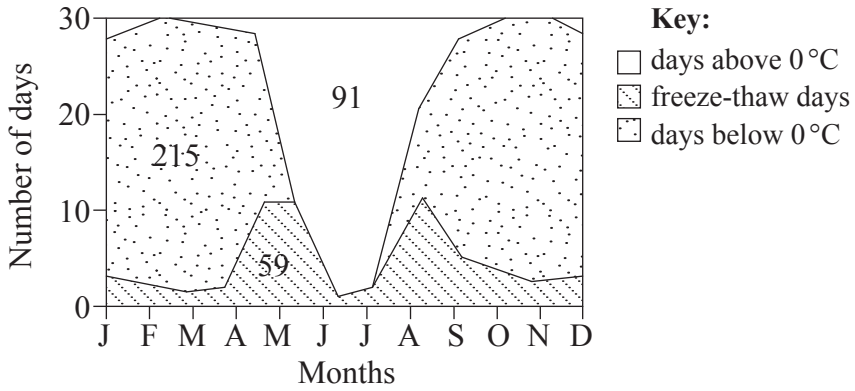

The diagram shows temperature conditions for a year in a periglacial region of the northern hemisphere.

[Source: *The Periglacial Environment* 3rd Edition, Hugh French.
©2007 John Wiley & Sons Ltd. Reproduced with permission of John Wiley & Sons Ltd.]

(a) (i) Define the term *freeze-thaw*. *[1]*

(ii) Describe the seasonal variations in the number of freeze-thaw days. *[3]*

(b) Explain the importance of freeze-thaw cycles and solifluction processes for the development of periglacial landforms. *[6]*

(c) Examine how the physical characteristics of any **one** extreme environment (glacial, periglacial, or hot, arid) affect resource development. *[10]*

Optional Theme D — Hazards and disasters – risk assessment and response

7. *If you choose to answer this question refer to the diagram on page 3 in the Resources Booklet.*

The diagram shows the structure of a typical hurricane (typhoon, tropical cyclone) in the northern hemisphere.

(a) Describe the atmospheric conditions in the eye and the eyewall of a typical hurricane. *[2+2]*

(b) Explain the conditions needed for the occurrence of a hurricane hazard event. *[6]*

(c) "Rich countries experience hazard events while poor countries experience disasters." Discuss this statement with reference to **one** named hazard type. *[10]*

8.

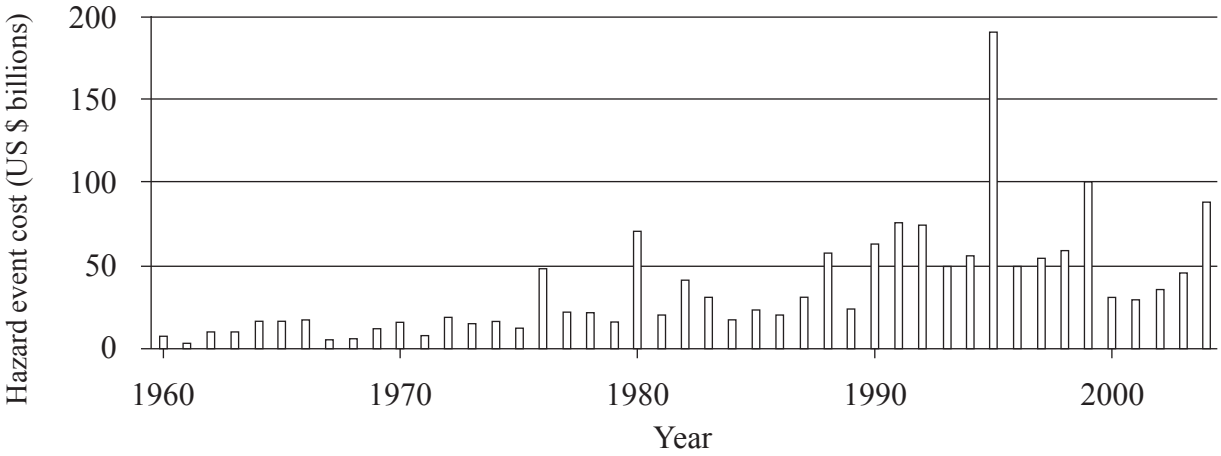

The graph shows the cost of hazard events worldwide in US dollars from 1960 to 2004.

[Source: *NASA Earth Observatory*, http://earthobservatory.nasa.gov/Features/RisingCost/]

(a) Describe the changes shown in the graph. *[4]*

(b) Explain the reasons for these changes. *[6]*

(c) Examine the different types of responses that occurred during **and** after a named disaster. (Do **not** refer to technological hazards in your answer.) *[10]*

Optional Theme E — Leisure, sport and tourism

9.

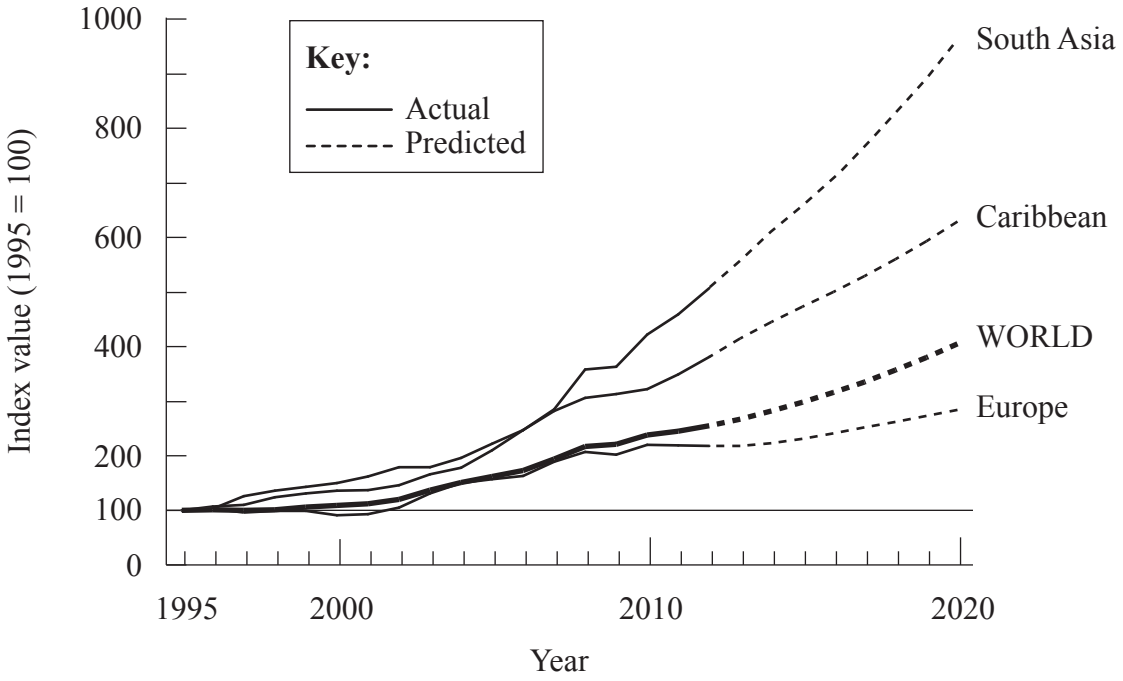

The graph shows government investment in tourism for selected regions from 1995 to 2020. All values are relative to the 1995 index of 100.

[Source: Adapted from World Travel and Tourism Council
http://www.wttc.org/]

(a) Describe the trends shown in the graph. *[4]*

(b) Using a located example, explain **two** strategies used to develop tourism in low-income countries. *[6]*

(c) For a country you have studied, to what extent do the economic benefits of tourism outweigh the environmental costs? *[10]*

10. (a) Outline **one** political and **one** economic factor that affect participation in sport. *[2+2]*

(b) Referring to a national sports league you have studied, explain the factors that have determined the home location of its teams. *[6]*

(c) To what extent can tourism ever be made sustainable? *[10]*

Optional Theme F — The geography of food and health

11. *If you choose to answer this question refer to the map on page 4 in the Resources Booklet.*

The map shows part of the global pattern of low calorie intake (undernourishment).

(a) Describe the difference between malnutrition and low calorie intake. *[2]*

(b) Describe the pattern of undernourishment shown on the map. *[4]*

(c) Explain **two economic** causes of food deficiency. *[2+2]*

(d) With reference to any **one** vector-borne, water-borne or sexually transmitted disease, compare its geographic impacts at the local and international scales. *[10]*

12. (a) Briefly describe what is meant by "obesity". *[2]*

(b) Suggest why heart disease is considered a "disease of affluence". *[4]*

(c) With the aid of a diagram or diagrams, explain the spatial process of a disease spreading through "diffusion by relocation". *[4]*

(d) Examine the factors which have led to more food becoming available in some areas in recent years. *[10]*

Optional Theme G — Urban environments

13. *If you choose to answer this question refer to the map on page 5 in the Resources Booklet.*

The map shows cities experiencing high or negative growth rates in countries with differing levels of urbanization.

(a) Identify the **two** major components of urban growth. *[2]*

(b) Referring to the map, describe the relationship between the level of urbanization and urban growth rate. *[3]*

(c) Explain the pull factors associated with counter-urbanization. *[5]*

(d) Discuss the challenges facing **one or more** cities experiencing rapid growth. *[10]*

14. *If you choose to answer this question refer to the map on pages 6 and 7 in the Resources Booklet.*

The map shows part of a city in Asia. The scale of the map is 1 : 20 000. The contour interval is 20 metres.

(a) Using map evidence, describe **two** characteristics of Area A which suggest it is a high-class residential area. *[2+2]*

(b) Using map evidence, suggest **three** reasons why Area B may be a suitable location for a manufacturing activity. *[2+2+2]*

(c) With reference to **one** named example, evaluate the success of a strategy designed to manage pollution in an urban area. *[10]*