HL Paper 2

Chemical kinetics involves an understanding of how the molecular world changes with time.

A catalyst provides an alternative pathway for a reaction, lowering the activation energy, E_a.

Sketch graphical representations of the following reactions, for X $\rightarrow$ products.

For the reaction below, consider the following experimental data.

$$2ClO_2(aq) + 2OH^-(aq) \rightarrow ClO_3^-(aq) + ClO_2^-(aq) + H_2O(l)$$

Experiment	Initial $[ClO_2(aq)]$ / mol dm^{-3}	Initial $[OH^-(aq)]$ / mol dm^{-3}	Initial rate / mol dm^{-3} s^{-1}
1	1.00×10^{-1}	1.00×10^{-1}	2.30×10^{-1}
2	5.00×10^{-2}	1.00×10^{-1}	5.75×10^{-2}
3	5.00×10^{-2}	3.00×10^{-2}	1.73×10^{-2}

Another reaction involving OH^- (aq) is the base hydrolysis reaction of an ester.

$$CH_3COOCH_2CH(aq) + OH^-(aq) \rightarrow CH_3COO^-(aq) + CH_3CH_2OH(aq)$$

A two-step mechanism has been proposed for the following reaction.

$$\text{Step 1:} \quad ClO^-(aq) + ClO^-(aq) \rightarrow ClO_2^-(aq) + Cl^-(aq)$$
$$\text{Step 2:} \quad ClO_2^-(aq) + ClO^-(aq) \rightarrow ClO_3^-(aq) + Cl^-(aq)$$

a. (i) Define the term *rate of reaction*. [4]

(ii) Temperature and the addition of a catalyst are two factors that can affect the rate of a reaction. State **two** other factors.

(iii) In the reaction represented below, state **one** method that can be used to measure the rate of the reaction.

$$ClO_3^-(aq) + 5Cl^-(aq) + 6H^+(aq) \rightarrow 3Cl_2(aq) + 3H_2O(l)$$

b. (i) Define the term *activation energy*, E_a. [4]

(ii)

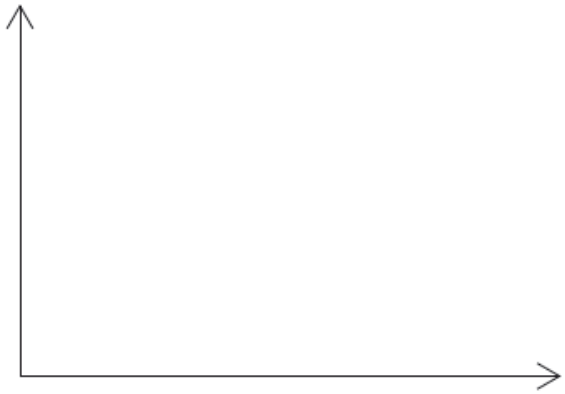

Sketch the **two** Maxwell–Boltzmann energy distribution curves for a fixed amount of gas at two different temperatures, T_1 and T_2 $(T_2 > T_1)$. Label **both** axes.

c.

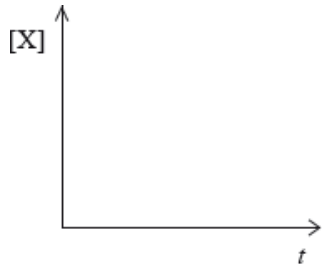

(i) Concentration of reactant X against time for a **zero-order** reaction. [3]

(ii)

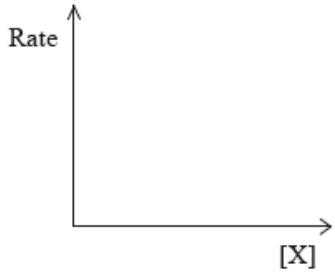

Rate of reaction against concentration of reactant X for a **zero-order** reaction.

(iii)

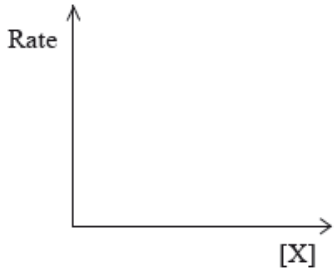

Rate of reaction against concentration of reactant X for a **first-order** reaction.

d. (i) Deduce the rate expression. [5]

(ii) Determine the rate constant, k, and state its units, using the data from Experiment 2.

(iii) Calculate the rate, in $\mathrm{mol\,dm^{-3}s^{-1}}$, when $[\mathrm{ClO_2(aq)}] = 1.50 \times 10^{-2}\ \mathrm{mol\,dm^{-3}}$ and $[\mathrm{OH^-(aq)}] = 2.35 \times 10^{-2}\ \mathrm{mol\,dm^{-3}}$.

e.i. Apply IUPAC rules to name the ester, $CH_3COOCH_2CH_3$(aq). [1]

e.ii. Describe **qualitatively** the relationship between the rate constant, *k*, and temperature, *T*. [1]

e.

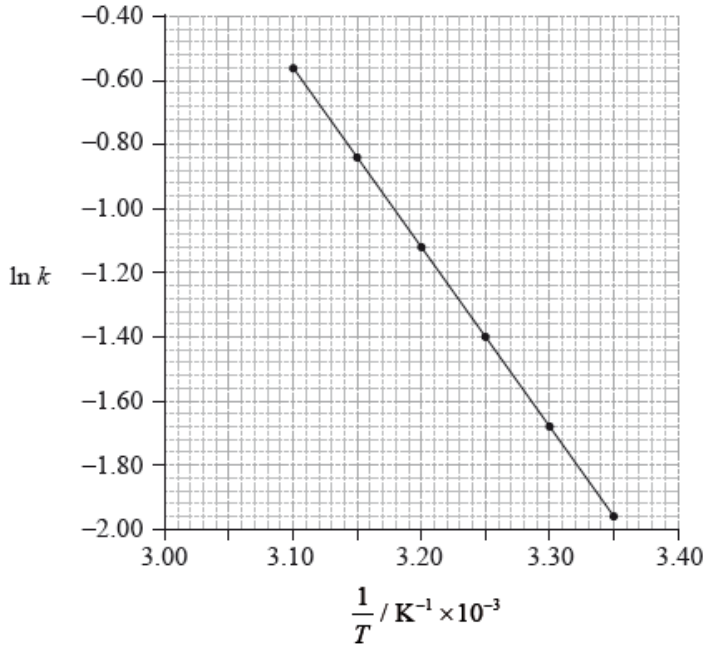

iii. The rate of this reaction was measured at different temperatures and the following data were recorded. [4]

Using data from the graph, determine the activation energy, E_a, correct to **three** significant figures and **state its units**.

f.i. Deduce the overall equation for the reaction. [1]

f.ii. Deduce the rate expression for each step. [2]

Step 1:

Step 2:

Consider the following list of organic compounds.

Compound 1: $CH_3CH_2CH(OH)CH_3$

Compound 2: $CH_3CH_2COCH_3$

Compound 3: $CH_3CH_2CH_2OH$

Compound 4: $CH_3CH_2CH_2CHO$

a. Apply IUPAC rules to state the names of the four compounds. [4]

Compound	Name
$CH_3CH_2CH(OH)CH_3$	.....
$CH_3CH_2COCH_3$	.....
$CH_3CH_2CH_2OH$	.....
$CH_3CH_2CH_2CHO$	.....

b. (i) Define the term *structural isomers*. [2]

(ii) Identify the two compounds in the list that are structural isomers of each other.

c. (i) Determine the organic product formed when each of the compounds is heated under reflux with excess acidified potassium dichromate(VI). [5]

If no reaction occurs write NO REACTION in the table.

Compound	Organic product
$CH_3CH_2CH(OH)CH_3$	.....
$CH_3CH_2COCH_3$	.....
$CH_3CH_2CH_2OH$	.....
$CH_3CH_2CH_2CHO$	.....

(ii) Describe the colour change during the reactions that occur in part (i).

f. (i) Pentanoic acid reacts with ethanol. State the structural formula of the organic product and the name of the functional group it contains. [3]

(ii) State the type of reaction in part (i).

g. Describe what is meant by a weak Brønsted-Lowry base, including an equation for the reaction of ammonia with water. [3]

The compound C_4H_7Cl can exhibit stereoisomerism.

The reaction between bromoethane, CH_3CH_2Br, and potassium cyanide is an example of a nucleophilic substitution reaction.

a.i. Draw the structural formulas of the **two** geometrical isomers of 1-chloro-but-2-ene. [2]

a.ii. Explain why 1-chloro-but-2-ene shows geometrical isomerism. [1]

a.iii. Draw the structural formula of **one** isomer of C_4H_7Cl that shows optical isomerism and identify the chiral carbon atom with an asterisk (*). [2]

c.i. State whether this reaction is S_N1 or S_N2. [1]

c.ii. Explain the mechanism of the reaction using curly arrows to represent the movement of electron pairs. [4]

c.iii. The organic product obtained in part (c) (ii) can be reduced to form an amine. State an equation for the reaction, naming the catalyst involved. [2]

Nitrogen and silicon belong to different groups in the periodic table.

Draw the Lewis structures, state the shapes and predict the bond angles for the following species.

Consider the molecule $HCONH_2$.

a.i. Distinguish in terms of electronic structure, between the terms *group* and *period*. [2]

a.ii. State the maximum number of orbitals in the $n = 2$ energy level. [1]

b.i. SiF_6^{2-} [3]

b.ii. NO_2^+ [3]

d. Explain, using diagrams, why NO_2 is a polar molecule but CO_2 is a non-polar molecule. [3]

f.ii. Explain the term *hybridization*. [1]

f.iii. Describe how σ and π bonds form. [2]

f.iv. State the type of hybridization of the carbon and nitrogen atoms in $HCONH_2$. [2]

But-2-ene belongs to the homologous series of the alkenes.

The time taken to produce a certain amount of product using different initial concentrations of C_4H_9Br and NaOH is measured. The results are shown in the following table.

Reaction	$[C_4H_9Br]$ / 10^{-2} mol dm^{-3}	[NaOH] / 10^{-3} mol dm^{-3}	t / s
A	1.0	2.0	46
B	2.0	2.0	23
C	2.0	4.0	23

a.i. Outline **three** features of a homologous series. [3]

a.ii. Describe a test to distinguish but-2-ene from butane, including what is observed in **each** case. [2]

a.iii. 2-bromobutane can be produced from but-2-ene. State the equation of this reaction using structural formulas. [1]

a.iv. State what is meant by the term *stereoisomers*. [1]

a.v. Explain the existence of geometrical isomerism in but-2-ene. [2]

c.i. Deduce the order of reaction with respect to C_4H_9Br and NaOH, using the data above. [3]

C_4H_9Br

NaOH:

c.ii. Deduce the rate expression. [1]

c.iii. Based on the rate expression obtained in (c) (ii) state the units of the rate constant, k. [1]

d.ii. Halogenalkanes can react with NaOH via S_N1 and S_N2 type mechanisms. Explain why C_4H_9Br reacts via the mechanism described in (d) (i). [1]

d.iii. Identify the rate-determining step of this mechanism. [1]

---

a.

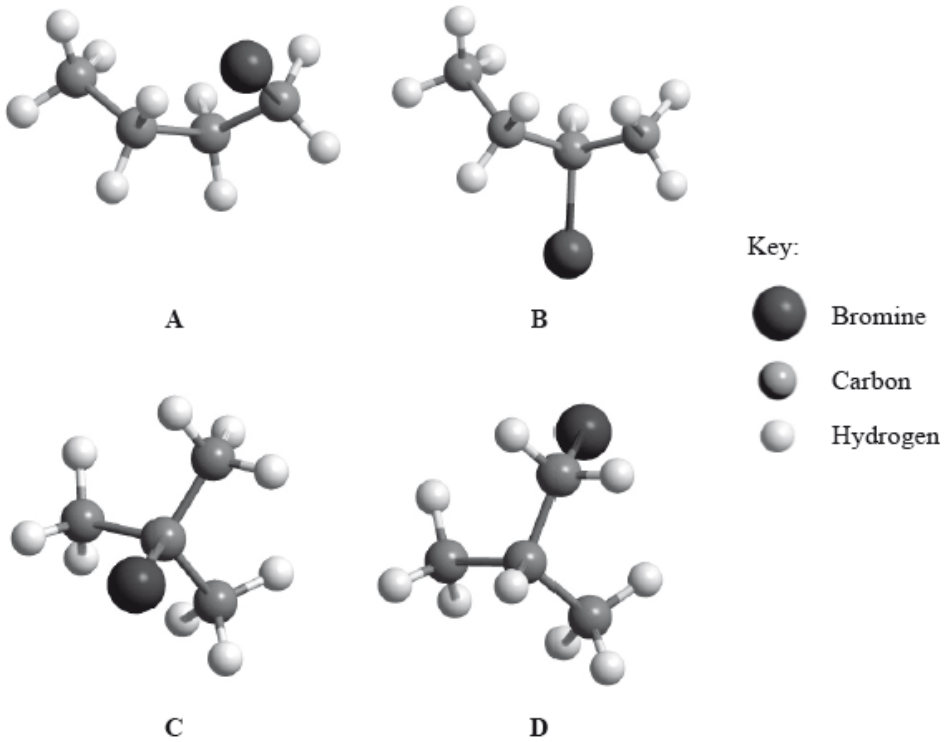

Below are **four structural** isomers with molecular formula C_4H_9Br. State the name of each of the isomers **a**, **b**, **c** and **D**. [4]

b.i. Identify the isomer(s) which will react with aqueous sodium hydroxide almost exclusively by an S_N1 mechanism. State the meaning of the symbols in the term S_N1 mechanism. [2]

b.ii. Using the formula RBr to represent a bromoalkane, state an equation for the rate determining step of this S_N1 reaction. [1]

b.iii. Identify one isomer that will react with aqueous sodium hydroxide almost exclusively by an S_N2 mechanism. Draw the mechanism for this reaction using curly arrows to represent the movement of electron pairs. Include the structural formulas of the transition state and the organic product. [4]

c. State and explain how the rates of the reactions in parts (b) (i) and (b) (iii) are affected when the concentration of the sodium hydroxide is doubled. [2]

d. State and explain how the rate of reaction of 1-bromobutane with sodium hydroxide compares with that of 1-chlorobutane with sodium hydroxide. [2]

e. Identify the isomer of C_4H_9Br that can exist as stereoisomers. Outline how a polarimeter will distinguish between the isomers, and how their physical and chemical properties compare. [5]

Ethanol has many industrial uses.

a. State an equation for the formation of ethanol from ethene and the necessary reaction conditions. [3]

Equation:

Conditions:

b.i. Define the term *average bond enthalpy*. [2]

b.ii. Ethanol can be used as a fuel. Determine the enthalpy of combustion of ethanol at 298 K, in $\mathrm{kJ\,mol^{-1}}$, using the values in table 10 of the data booklet, assuming all reactants and products are gaseous. [4]

c. Students can also measure the enthalpy of combustion of ethanol in the laboratory using calorimetry. Suggest the major source of systematic error in these procedures. [1]

d. State the equation for the acid-catalysed reaction of ethanol with propanoic acid and state the name of the organic product. [2]

Equation:

Name of the organic product:

e.i. A polyester can be formed when ethane-1,2-diol reacts with benzene-1,4-dicarboxylic acid. [2]

Deduce the structure of the repeating unit and state the other product formed.

Repeating unit:

Other product:

e.ii. State the type of polymerization that occurs. [1]

f.i. The standard enthalpy change of combustion, ΔH_c^Θ, of propanoic acid is $-1527\ \mathrm{kJ\,mol^{-1}}$. Determine the standard enthalpy change of formation of propanoic acid, in $\mathrm{kJ\,mol^{-1}}$, using this information and data from table 12 of the data booklet. [4]

f.ii. Deduce, giving a reason, the sign of the standard entropy change of the system for the formation of propanoic acid from its elements. [2]

g. Identify **three** allotropes of carbon and describe their structures. [4]

Geometrical isomerism and optical isomerism are two sub-groups of stereoisomerism in organic chemistry.

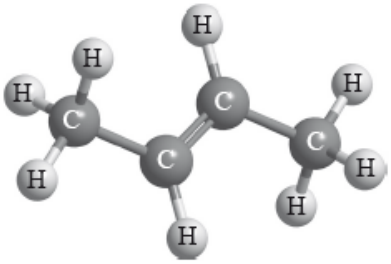

Compound **P** has the following three-dimensional structure. **P** also has geometrical isomers.

P

Menthol can be used in cough medicines. The compound contains C, H and O only.

a. Describe what is meant by the term *stereoisomers*. [1]

b.

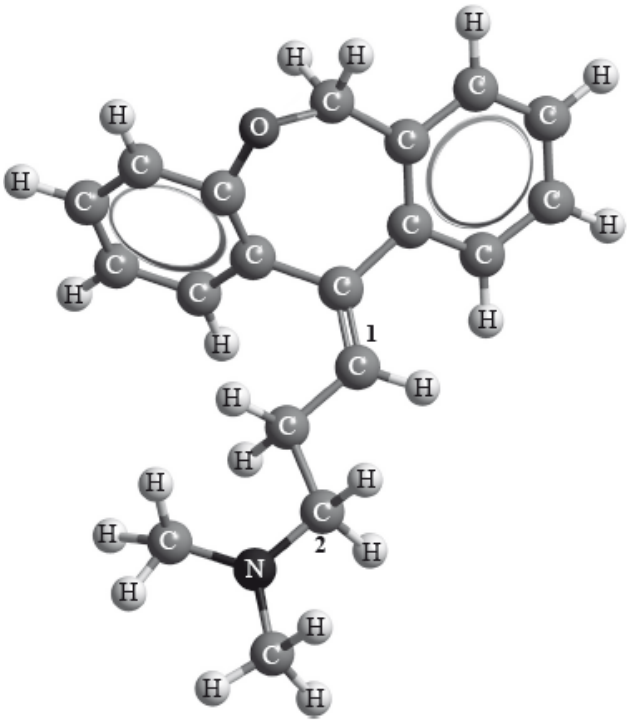

Geometrical isomers have different physical properties and many drugs, such as doxepin (which has antidepressant properties), have geometrical isomers. [1]

Example of a geometrical isomer of doxepin

For each of the carbon atoms labelled **1** and **2** in doxepin, deduce the type of hybridization involved (sp, sp^2 or sp^3).

1:

2:

c.

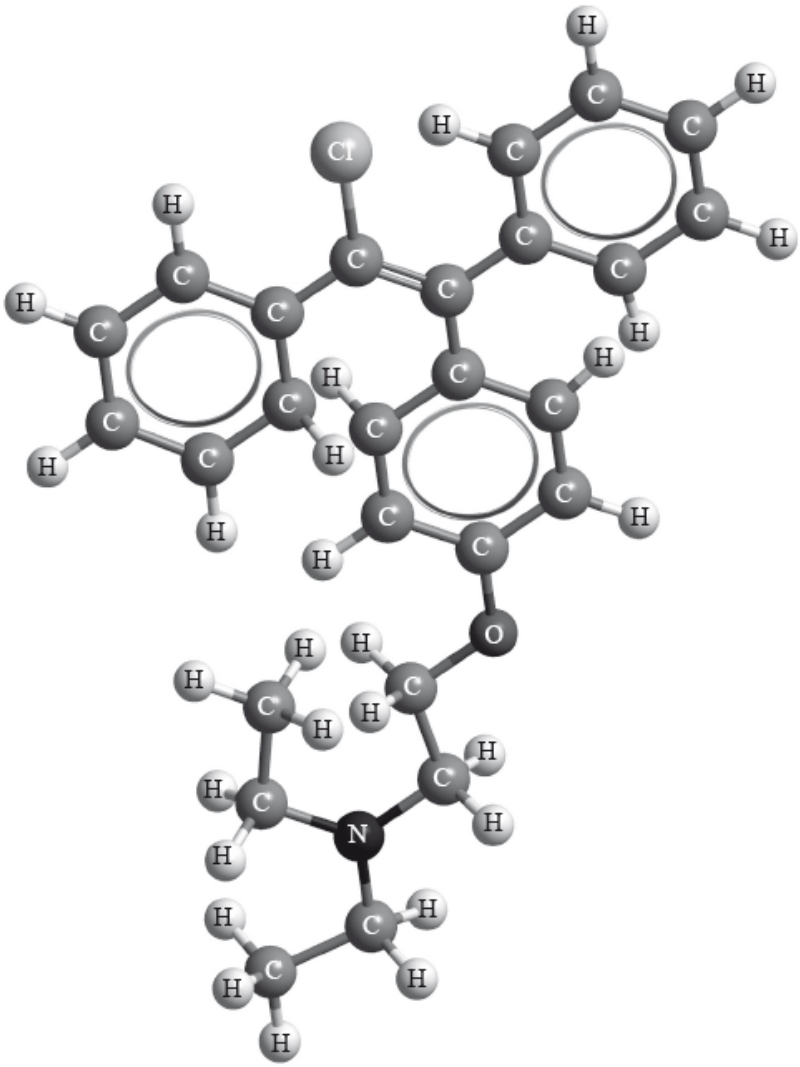

Clomifene, a fertility drug, whose three-dimensional structure is represented below, also has geometrical isomers. [1]

Identify the name of **one** functional group present in clomifene.

d.i. Draw any **two** other isomers of **P**. [2]

d.ii Apply IUPAC rules to state the names of all the straight-chain isomers of compounds of molecular formula C_4H_8 (including **P**). [2]

d.iii State the structural formula of the organic products, **Q**, **R**, **S** and **T**, formed in the following reactions. [4]

$$CH_3CH{=}CHCH_3 \quad + \quad HBr\,(g) \longrightarrow \mathbf{Q}$$

Q:

$$CH_3CH{=}CHCH_3 \xrightarrow[(2)\ H_2O(l)]{(1)\ \text{concentrated } H_2SO_4(aq)} \mathbf{R}$$

R:

$$CH_3CH{=}CHCH_3 \quad + \quad Br_2\,(aq) \longrightarrow \mathbf{S}$$

S:

$$\mathbf{Q} \quad + \quad OH^-\,(aq) \longrightarrow \mathbf{T}$$

T:

d.iv. Suggest **one** suitable mechanism for the reaction of **Q** with aqueous sodium hydroxide to form **T**, using curly arrows to represent the movement of electron pairs. [4]

d.v. State the structural formula of the organic product formed, **U**, when **R** is heated under reflux with acidified potassium dichromate(VI). [1]

d.vi. Apply IUPAC rules to state the name of this product, **U**. [1]

e.i. When a 6.234×10^{-2} g of the compound was combusted, 1.755×10^{-1} g of carbon dioxide and 7.187×10^{-2} g of water were produced. Determine the molecular formula of the compound showing your working, given that its molar mass is $M = 156.30\ \mathrm{g\,mol^{-1}}$. [4]

e.ii. Menthol occurs naturally and has several isomers. State the structural feature of menthol which is responsible for it having enantiomers. [1]

e.iii. State the instrument used to distinguish between each of the two enantiomers, and how they could be distinguished using this instrument. [1]

e.iv. Compare the physical and chemical properties of enantiomers. [2]

Physical properties:

Chemical properties:

The standard electrode potential for a half-cell made from iron metal in a solution of iron(II) ions, $Fe^{2+}(aq)$, has the value $-0.45\ V$.

Consider the following table of standard electrode potentials.

	$E^{\ominus}$ / V
$Fe^{2+}(aq) + 2e^- \rightleftharpoons Fe(s)$	−0.45
$Sn^{2+}(aq) + 2e^- \rightleftharpoons Sn(s)$	−0.14
$H^+(aq) + e^- \rightleftharpoons \frac{1}{2}H_2(g)$	0.00
$Sn^{4+}(aq) + 2e^- \rightleftharpoons Sn^{2+}(aq)$	+0.15
$Fe^{3+}(aq) + e^- \rightleftharpoons Fe^{2+}(aq)$	+0.77
$Ag^+(aq) + e^- \rightleftharpoons Ag(s)$	+0.80
$\frac{1}{2}Br_2(l) + e^- \rightleftharpoons Br^-(aq)$	+1.07

From the list above:

An acidified solution of potassium dichromate is often used as an oxidizing agent in organic chemistry. During the oxidation reaction of ethanol to ethanal the dichromate ion is reduced to chromium(III) ions according to the following **unbalanced** half-equation.

$$Cr_2O_7^{2-}(aq) + H^+(aq) + e^- \rightarrow Cr^{3+}(aq) + H_2O(l)$$

Sodium metal can be obtained by the electrolysis of molten sodium chloride.

a.i. Define *standard electrode potential*. [2]

a.ii. Explain the significance of the minus sign in $-0.45\ V$. [1]

b.i. State the species which is the strongest oxidizing agent. [1]

b.ii. Deduce which species can reduce $Sn^{4+}(aq)$ to $Sn^{2+}(aq)$ but will not reduce $Sn^{2+}(aq)$ to Sn(s) under standard conditions. [1]

b.iii. Deduce which species can reduce $Sn^{2+}(aq)$ to Sn(s) under standard conditions. [1]

c.i. Draw a labelled diagram of a voltaic cell made from an Fe (s) / $Fe^{2+}(aq)$ half-cell connected to an Ag(s) / $Ag^+(aq)$ half-cell operating under standard conditions. In your diagram identify the positive electrode (cathode), the negative electrode (anode) and the direction of electron flow in the external circuit. [5]

c.ii. Deduce the equation for the chemical reaction occurring when the cell in part (c) (i) is operating under standard conditions and calculate the voltage produced by the cell. [2]

d.i. Describe the colour change that will be observed in the reaction. [1]

d.ii. Deduce the oxidation number of chromium in $Cr_2O_7^{2-}$. [1]

d.iii. State the balanced half-equation for the reduction of dichromate ions to chromium(III) ions. [1]

d.iv. Deduce the half-equation for the oxidation of ethanol to ethanal and hence the overall redox equation for the oxidation of ethanol to ethanal by acidified dichromate ions. [3]

d.v. Explain why it is necessary to carry out the reaction under acidic conditions. [1]

d.vi. Identify the organic product formed if excess potassium dichromate is used and the reaction is carried out under reflux. [1]

e.i. Explain why it is very difficult to obtain sodium from sodium chloride by any other method. [2]

e.ii. Explain why an aqueous solution of sodium chloride cannot be used to obtain sodium metal by electrolysis. [2]

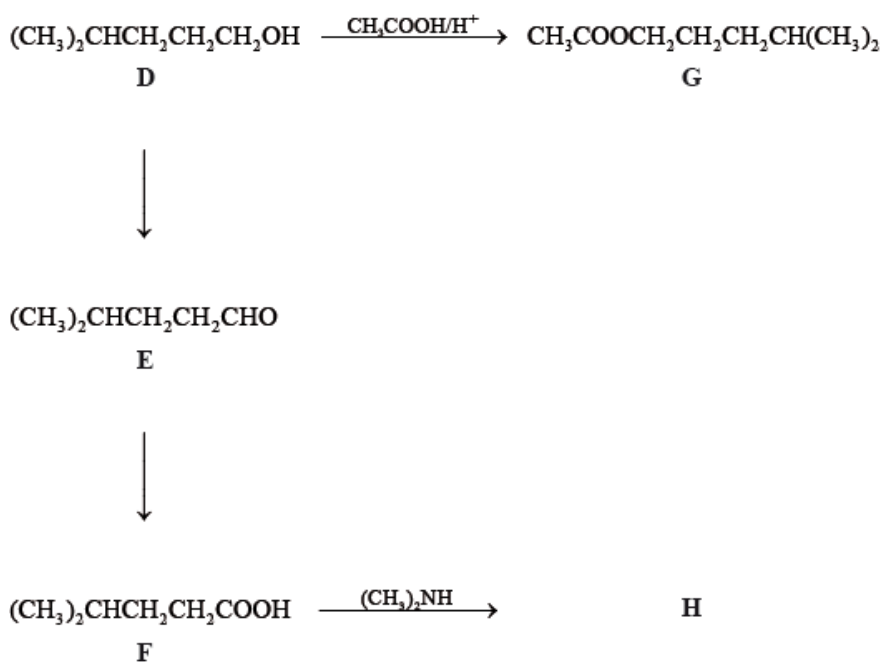

Consider the following reactions.

b.i. State the IUPAC names of each of the compounds, **D**, **E**, **F** and **G**. [2]

D:

E:

F:

G:

b.iii. State the reagents and reaction conditions used to convert **D** to **E** and **D** to **F** directly. [2]

b.iv. Discuss the volatility of **E** compared to **F**. [3]

Two groups of students (Group A and Group B) carried out a project* on the chemistry of some group 7 elements (the halogens) and their compounds.

* Adapted from J Derek Woollins, (2009), Inorganic Experiments and Open University, (2008), Exploring the Molecular World.

In this project the students explored several aspects of the chemistry of the halogens. In the original preparation of ICl(l), they observed the yellow-green colour of chlorine gas, $Cl_2(g)$, reacting with solid iodine, $I_2(s)$.

e. When iodine reacts with excess chlorine, $\mathrm{ICl_3}$ can form. Deduce the Lewis (electron dot) structure of $\mathrm{ICl_3}$ and $\mathrm{ICl_2^-}$ and state the name of the shape of each species. [4]

	$\mathrm{ICl_3}$	$\mathrm{ICl_2^-}$
Lewis structure		
Name of shape		

f.i. State the **full** electron configuration of iodine $(Z = 53)$. [1]

f.iii. One important use of chlorine is in the synthesis of poly(chloroethene), PVC. Identify the monomer used to make PVC and state **one** of the uses of PVC. [2]

Monomer:

Use:

Oxidation and reduction can be defined in terms of electron transfer or oxidation numbers.

A reactivity series can be experimentally determined by adding the metals W, X, Y and Z to solutions of these metal ions. The following reactions were observed:

$$\mathrm{W^{2+}(aq) + X(s) \rightarrow W(s) + X^{2+}(aq)}$$
$$\mathrm{Y(s) + W^{2+}(aq) \rightarrow Y^{2+}(aq) + W(s)}$$

$Z^{2+}(aq) + W(s) \rightarrow Z(s) + W^{2+}(aq)$

$Y(s) + X^{2+}(aq) \rightarrow Y^{2+}(aq) + X(s)$

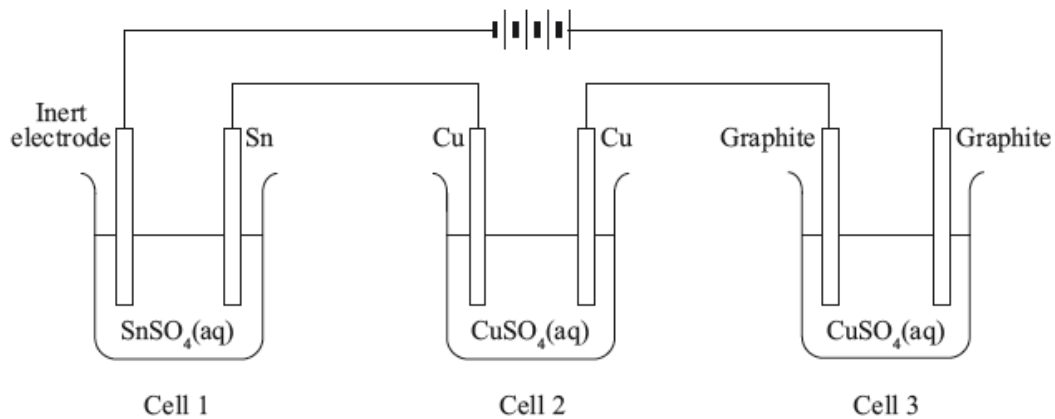

A student carries out the electrolysis of aqueous potassium iodide, KI, using inert electrodes.

Three electrolytic cells were set up in series (one cell after the other), as shown below.

All of the solutions had a concentration of $1.00\ \mathrm{mol\,dm^{-3}}$.

a. Alcohols with the molecular formula C_4H_9OH occur as four structural isomers. Three of the isomers can be oxidized with acidified potassium dichromate solution to form compounds with the molecular formula C_4H_8O. [9]

(i) Deduce the half-equation for the oxidation of the alcohol C_4H_9OH.

(ii) Deduce the overall equation for the redox reaction.

(iii) Two of the isomers with the molecular formula C_4H_9OH can be oxidized further to form compounds with the molecular formula $C_4H_8O_2$. Deduce the structural formulas of these two isomers.

(iv) One isomer cannot be oxidized by acidified potassium dichromate solution.

Deduce its structural formula, state its name and identify it as a primary, secondary or tertiary alcohol.

Name:

Alcohol:

(v) All isomers of the alcohol C_4H_9OH undergo complete combustion. State an equation for the complete combustion of C_4H_9OH.

b. (i) Deduce the order of reactivity of these four metals, from the least to the most reactive. [6]

(ii) A voltaic cell is made by connecting a half-cell of X in $XCl_2(aq)$ to a half-cell of Z in $ZCl_2(aq)$. Deduce the overall equation for the reaction taking place when the cell is operating.

(iii) The standard electrode potential for $Z^{2+}(aq) + 2e^- \rightleftharpoons Z(s)$ is $+0.20\ V$. State which species is oxidized when this half-cell is connected to a standard hydrogen electrode.

(iv) Describe the standard hydrogen electrode including a fully labelled diagram.

c. (i) State the half-equation for the reaction that occurs at each electrode. [4]

Positive electrode (anode):

Negative electrode (cathode):

(ii) Suggest, giving a reason, what would happen if the electrodes were changed to aluminium.

d. (i) Determine the mass of copper produced at one of the electrodes in cell 2 if the tin electrode in cell 1 decreased in mass by 0.034 g. [6]

(ii) Compare the colour and the pH of the solutions in cells 2 and 3 after the current has been flowing for one hour.

(iii) Explain your answer given for part (d) (ii).

Colour:

pH:

Some of the most important processes in chemistry involve acid-base reactions.

a.i. Calculate the K_a value of benzoic acid, C_6H_5COOH, using Table 15 in the Data Booklet. [1]

a.ii. Based on its K_a value, state and explain whether benzoic acid is a strong or weak acid. [2]

a.iii. Determine the hydrogen ion concentration and the pH of a $0.010\ \mathrm{mol\,dm^{-3}}$ benzoic acid solution. State **one** assumption made in your calculation. [4]

Bromomethane was used as a pesticide until it was found to be ozone-depleting.

a. State the equation for the reaction between methane and bromine to form bromomethane. [1]

b.i. Explain, using equations, the complete free-radical mechanism for the reaction of methane with bromine, including necessary reaction conditions. [4]

b.ii. Bromomethane reacts with aqueous sodium hydroxide. State the organic product of this reaction. [1]

c. Explain why the rate of the reaction between iodomethane, CH_3I, and NaOH(aq) is faster than the rate of the reaction between CH_3Br and NaOH(aq). [2]

d.i. Bromine can be produced by the electrolysis of **molten** sodium bromide. [2]

Deduce the half-equation for the reaction at each electrode.

Positive electrode (anode):

Negative electrode (cathode):

d.ii. Predict the products formed at the electrodes during the electrolysis of concentrated **aqueous** sodium bromide. [2]

Positive electrode (anode):

Negative electrode (cathode):

e. Bromine reacts with aqueous sodium iodide. [1]

$$Br_2(aq) + 2NaI(aq) \rightarrow I_2(aq) + 2NaBr(aq)$$

Identify the oxidizing agent in this reaction.

f.i. Define the term *standard electrode potential,* E^{Θ}. [1]

f.ii. Draw a labelled diagram for the voltaic cell in which the following reaction occurs. [4]

$$Mg(s) + Cu^{2+}(aq) \rightarrow Mg^{2+}(aq) + Cu(s)$$

Include in your answer the direction of electron flow and the polarity of the electrodes.

f.iii. A student measures a voltage of 2.65 V in the voltaic cell formed between magnesium and copper half-cells using a digital voltmeter. [2]

State the random uncertainty of this value, in V, and the number of significant figures in the answer.

Random uncertainty:

Significant figures:

f.iv. Outline how the student can reduce the random error in her results. [1]

g. Determine the standard enthalpy change of formation, $\Delta H_f^\ominus$, of NaCl(s), in $\mathrm{kJ\,mol^{-1}}$, using a Born-Haber cycle and tables 7, 10 and 13 of the data booklet. The standard enthalpy change of atomization (standard enthalpy change of sublimation), $\Delta H_{at}^\ominus$, of Na(s) is $+108\ \mathrm{kJ\,mol^{-1}}$. [4]

The pK_a value for propanoic acid is given in Table 15 of the Data Booklet.

a.i. State the equation for the reaction of propanoic acid with water. [1]

a.ii. Calculate the hydrogen ion concentration (in $\mathrm{mol\,dm^{-3}}$) of an aqueous solution of $0.100\ \mathrm{mol\,dm^{-3}}$ propanoic acid. [2]

b.

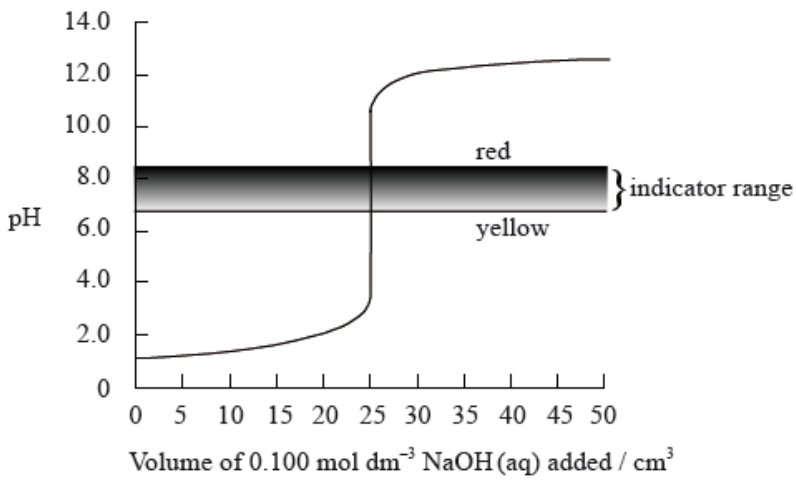

The graph below shows a computer simulation of a titration of $25.0\ \mathrm{cm^3}$ of $0.100\ \mathrm{mol\,dm^{-3}}$ hydrochloric acid with $0.100\ \mathrm{mol\,dm^{-3}}$ sodium hydroxide and the pH range of phenol red indicator. [3]

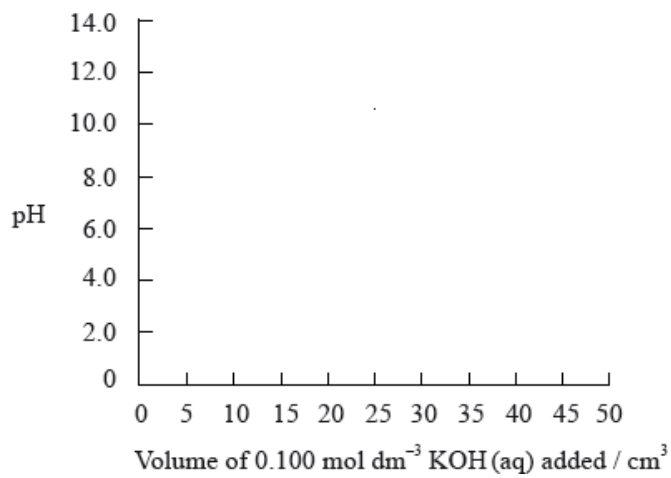

Sketch the graph that would be obtained for the titration of $25.0\ \mathrm{cm^3}$ of $0.100\ \mathrm{mol\,dm^{-3}}$ propanoic acid with $0.100\ \mathrm{mol\,dm^{-3}}$ potassium hydroxide using bromophenol blue as an indicator. (The pH range of bromophenol blue can be found in Table 16 of the Data Booklet).

Consider the structure and bonding in $MgCl_2$ and PCl_5.

For each of the species PBr_3 and SF_6:

b.i. State and explain the difference in the electrical conductivity in the liquid state of the two chlorides. [3]

c. (i) deduce the Lewis structure. [8]

(ii) predict the shape and bond angle.

(iii) predict and explain the molecular polarity.

PBr_3	SF_6
(i) Lewis structure:	(i) Lewis structure:
(ii) Shape:	(ii) Shape: .....
Bond angle:	Bond angle: .....
(iii) Polarity:	(iii) Polarity: .....
Explanation:	Explanation: ....

d.i. Compare the formation of sigma (σ) and pi (π) bonds between the carbon atoms in a molecule of ethyne. [2]

Esters and amides can be produced by condensation reactions.

Under certain conditions but-2-ene can react with water to form butan-2-ol.

a.i. State the names of **two** organic compounds required to produce ethyl methanoate and state suitable reaction conditions. [2]

a.ii. Deduce the structure of the simplest repeating unit of the polymer formed from the reaction between 1,6-diaminohexane and hexane-1,6-dioic acid and state **one** use of this product. [3]

b.iii. State and explain how the rate of step **II** would differ if 2-chlorobutane was used instead of 2-bromobutane. [1]

In an experiment conducted at 25.0 °C, the initial concentration of propanoic acid and methanol were $1.6\ \mathrm{mol\,dm^{-3}}$ and $2.0\ \mathrm{mol\,dm^{-3}}$ respectively.

Once equilibrium was established, a sample of the mixture was removed and analysed. It was found to contain $0.80\ \mathrm{mol\,dm^{-3}}$ of compound **X**.

a. Two compounds, **A** and **D**, each have the formula $\mathrm{C_4H_9Cl}$. [5]

Compound **A** is reacted with dilute aqueous sodium hydroxide to produce compound **B** with a formula of $\mathrm{C_4H_{10}O}$. Compound **B** is then oxidized with acidified potassium

manganate(VII) to produce compound **C** with a formula of $\mathrm{C_4H_8O}$. Compound **C** resists further oxidation by acidified potassium manganate(VII).

Compound **D** is reacted with dilute aqueous sodium hydroxide to produce compound **E** with a formula of $\mathrm{C_4H_{10}O}$. Compound **E** does not react with acidified potassium manganate(VII).

Deduce the structural formulas for compounds **A**, **B**, **C**, **D** and **E**.

A:

B:

C:

D:

E:

b. Deduce an equation for the reaction between propanoic acid and methanol. Identify the catalyst and state the name of the organic compound, **X**, formed. [4]

c.i. Calculate the concentrations of the other three species present at equilibrium. [3]

c.ii. State the equilibrium constant expression, K_c, and calculate the equilibrium constant for this reaction at 25.0 °C. [2]

d.i. 2-chloro-3-methylbutane reacts with sodium hydroxide via an $\mathrm{S_N2}$ mechanism. Explain the mechanism by using curly arrows to represent the movement of electron pairs. [4]

d.ii. Explain why the hydroxide ion is a better nucleophile than water. [2]

d.iii. 1-chlorobutane can be converted to a pentylamine via a two stage process. Deduce equations for each step of this conversion including any catalyst required **and** name the organic product produced at **each** stage. [5]

Two students were asked to use information from the Data Booklet to calculate a value for the enthalpy of hydrogenation of ethene to form ethane.

$$C_2H_4(g) + H_2(g) \rightarrow C_2H_6(g)$$

John used the average bond enthalpies from Table 10. Marit used the values of enthalpies of combustion from Table 12.

b. Determine the value for the enthalpy of hydrogenation of ethene using the values for the enthalpies of combustion of ethene, hydrogen and ethane given in Table 12. [2]

c. Suggest **one** reason why John's answer is slightly less accurate than Marit's answer and calculate the percentage difference. [2]

An acidic sample of a waste solution containing Sn^{2+}(aq) reacted completely with $K_2Cr_2O_7$ solution to form Sn^{4+}(aq).

a.v. Identify one organic functional group that can react with acidified $K_2Cr_2O_7$(aq). [1]

b.i. Corrosion of iron is similar to the processes that occur in a voltaic cell. The initial steps involve the following half-equations: [1]

$$Fe^{2+}(aq) + 2e^- \rightleftharpoons Fe(s)$$

$$\frac{1}{2}O_2(g) + H_2O(l) + 2e^- \rightleftharpoons 2OH^-(aq)$$

Calculate E^θ, in V, for the spontaneous reaction using section 24 of the data booklet.

b.ii. Calculate the Gibbs free energy, ΔG^θ, in kJ, which is released by the corrosion of 1 mole of iron. Use section 1 of the data booklet. [2]

b.iii. Explain why iron forms many different coloured complex ions. [3]

c. Zinc is used to galvanize iron pipes, forming a protective coating. Outline how this process prevents corrosion of the iron pipes. [1]

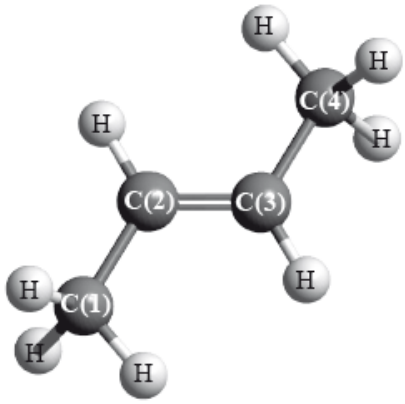

But-2-ene is a straight-chain alkene with formula C_4H_8. The molecule contains both σ and π bonds.

The polymerization of the alkenes is one of the most significant reactions of the twentieth century.

a. (i) Explain the formation of the π bond. [3]

(ii) For each of the carbon atoms, C(1) and C(2), identify the type of hybridization shown.

C(1):

C(2):

b. But-2-ene shows geometrical isomerism. Draw the structural formula and state the name of the other geometrical isomer. [2]

c. Identify the structural formula of an isomer of but-2-ene which does not decolourize bromine water, $Br_2(aq)$. [1]

d. (i) Outline **two** reasons why the polymers of the alkenes are of economic importance. [6]

(ii) State the type of polymerization reaction shown by the alkene in part (a).

(iii) Deduce the structure of the resulting polymer showing **three** repeating units.

(iv) Explain why monomers are often gases or volatile liquids, but polymers are solids.

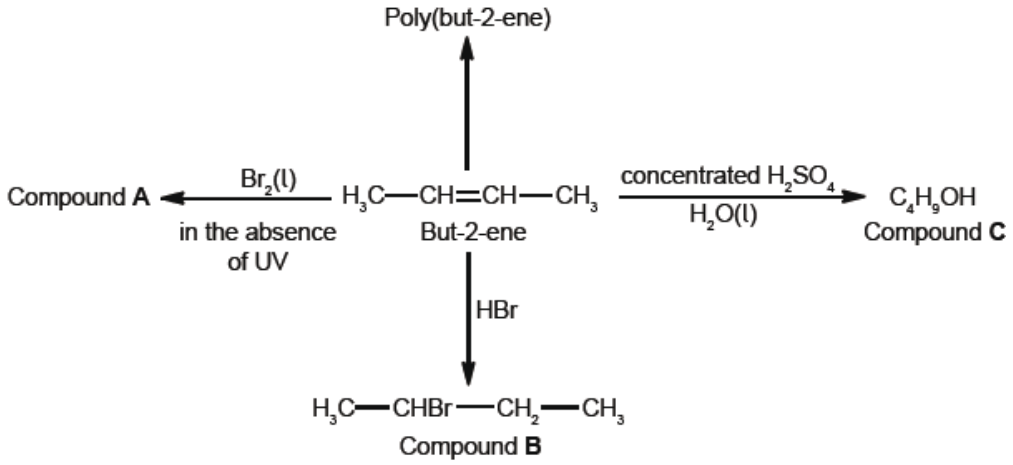

Some reactions of but-2-ene are given below.

But-2-ene can exist as two geometrical isomers. Cis-trans is a form of stereoisomerism.

a.i. Deduce the full structural formula of compound **A**. [1]

a.ii. Apply IUPAC rules to name compound **A**. [1]

a.iii. Describe the colour change observed when excess but-2-ene reacts with bromine to form compound **A**. [1]

b. (i) Outline **two** reasons why the polymerization of alkenes is of economic importance. [3]

(ii) Identify the structure of the repeating unit of poly(but-2-ene).

c.i. Compound **C**, C_4H_9OH, can also be formed by reacting compound **B**, $CH_3CHBrCH_2CH_3$, with aqueous potassium hydroxide. This reaction proceeds by both S_N1 and S_N2 mechanisms. Explain the S_N2 mechanism, using curly arrows to represent the movement of electron pairs. [4]

c.ii. Explain why the hydroxide ion is a better nucleophile than water. [2]

e. Compound **C**, C_4H_9OH, can be oxidized by acidified potassium dichromate(VI) to form compound **F**. [2]

(i) State the name of the functional group present in compound **F**.

(ii) Deduce the structural formula of an alcohol which is a structural isomer of compound **C** and **cannot** be oxidized by acidified potassium dichromate(VI).

f. Explain why but-2-ene is more volatile than compound **C**. [2]

g. Deduce the equation for the complete combustion of compound **C**. [1]

h.i. Define the term *stereoisomers*. [1]

h.ii. State the conditions needed for a compound to show cis-trans. [2]

h.iii. Draw the structures of the two geometrical isomers of but-2-ene, clearly identifying each as *cis* or *trans*. [2]

In some countries, ethanol is mixed with gasoline (petrol) to produce a fuel for cars called gasohol.

Deduce a two-step synthesis for each of the following conversions. For each step, state the structural formulas of all reactants and products and state the conditions used in the reactions.

b.i. Ethanol to ethyl ethanoate. [2]

b.ii. Propene to propanone. [2]

c.

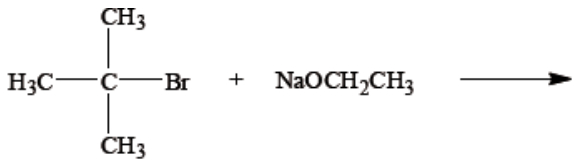

The reagents used in an elimination reaction are shown below. [3]

Explain the mechanism of this reaction using curly arrows to represent the movement of electron pairs.

d.i. Describe *geometrical isomerism*. [1]

d.ii. Draw the geometrical isomers of but-2-ene. [2]

d.iii. Draw the two enantiomers of butan-2-ol. [2]

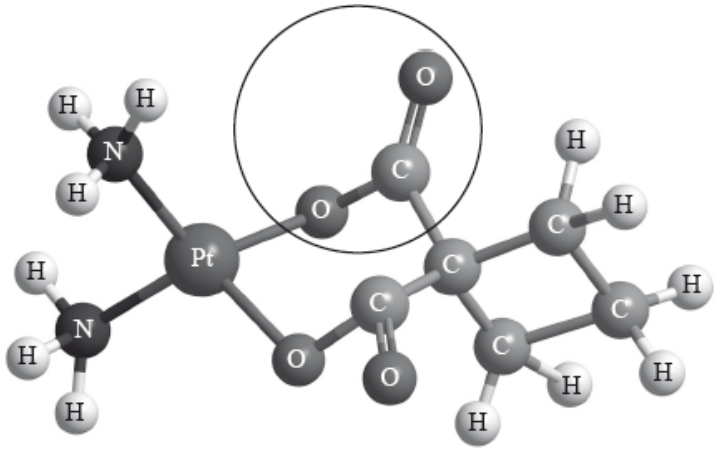

Carboplatin used in the treatment of lung cancer has the following three-dimensional structure.

Elemental platinum has electrons occupying s, p, d and f atomic orbitals.

a. Identify the name of the functional group circled in the structure of carboplatin. [1]

b. State the type of bonding between platinum and nitrogen in carboplatin. [1]

c.i. Draw the shape of an s orbital and a p_x orbital. Label the *x*, *y* and *z* axes on each diagram. [2]

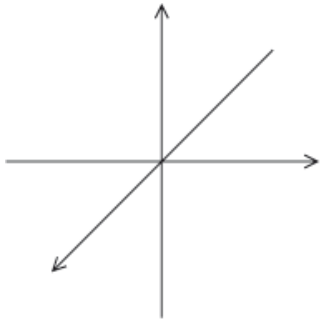

s orbital

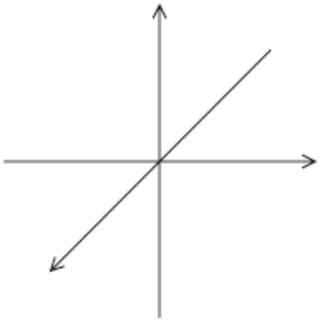

p_x orbital

c.ii. State the maximum number of orbitals in the $n = 4$ energy level. [1]

d. A number of ruthenium-based anti-cancer drugs have also been developed. State the **full** electron configuration of the ruthenium(II) ion, Ru^{2+}. [1]

e. Iron is in the same group in the periodic table as ruthenium. [1]

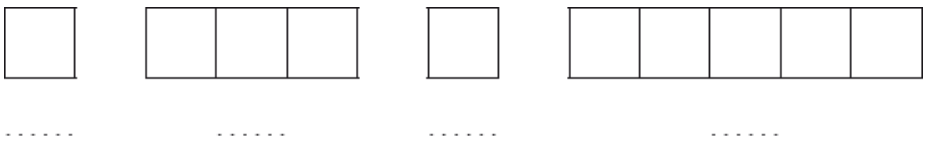

Construct the orbital diagram (using the arrow-in-box notation) for iron, showing the electrons in the $n = 3$ and $n = 4$ energy levels only **and** label each sub-level on the diagram.

Consider the following sequence of reactions.

$$RCH_3 \xrightarrow{reaction1} RCH_2Br \xrightarrow{reaction2} RCH_2OH$$

RCH_3 is an unknown alkane in which R represents an alkyl group.

All the isomers can by hydrolysed with aqueous sodium hydroxide solution. When the reaction of one of these isomers, **X**, was investigated the following kinetic data were obtained.

Experiment	Initial [X] / mol dm^{-3}	Initial [OH$^-$] / mol dm^{-3}	Initial rate of reaction / mol dm^{-3} min^{-1}
1	2.0×10^{-2}	2.0×10^{-2}	4.0×10^{-3}
2	2.0×10^{-2}	4.0×10^{-2}	4.0×10^{-3}
3	4.0×10^{-2}	4.0×10^{-2}	8.0×10^{-3}

a. The alkane contains 82.6% by mass of carbon. Determine its empirical formula, showing your working. [3]

b. A 1.00 g gaseous sample of the alkane has a volume of 385 cm^3 at standard temperature and pressure. Deduce its molecular formula. [2]

c. State the reagent and conditions needed for *reaction 1*. [2]

d. *Reaction 1* involves a free-radical mechanism. Describe the stepwise mechanism, by giving equations to represent the initiation, propagation and termination steps. [4]

e. The mechanism in *reaction 2* is described as S_N2. Explain the mechanism of this reaction using curly arrows to show the movement of electron pairs, and draw the structure of the transition state. [3]

f. There are four structural isomers with the molecular formula C_4H_9Br. One of these structural isomers exists as two optical isomers. Draw diagrams to represent the three-dimensional structures of the two optical isomers. [2]

g. (i) Deduce the rate expression for the reaction. [9]

(ii) Determine the value of the rate constant for the reaction and state its units.

(iii) State the name of isomer **X** and explain your choice.

(iv) State equations for the steps that take place in the mechanism of this reaction and state which of the steps is slow and which is fast.

---

a.i. Ethanol is a primary alcohol that can be oxidized by acidified potassium dichromate(VI). Distinguish between the reaction conditions needed to produce ethanal and ethanoic acid. [2]

Ethanal:

Ethanoic acid:

a.ii. Determine the oxidation number of carbon in ethanol and ethanal. [2]

Ethanol:

Ethanal:

a.iii. Deduce the half-equation for the oxidation of ethanol to ethanal. [1]

a.iv. Deduce the overall redox equation for the reaction of ethanol to ethanal with acidified potassium dichromate(VI). [2]

b. Ethanol can be made by reacting aqueous sodium hydroxide with bromoethane. [4]

Explain the mechanism for this reaction, using curly arrows to represent the movement of electron pairs.

c.i. Determine the orders of reaction of the reactants and the overall rate expression for the reaction between 2-bromobutane and aqueous sodium hydroxide using the data in the table. [2]

Experiment	[NaOH] / mol dm^{-3}	[C_4H_9Br] / mol dm^{-3}	Rate / mol dm^{-3} s^{-1}
1	1.00	1.00	1.66×10^{-3}
2	0.50	1.00	8.31×10^{-4}
3	0.25	0.25	1.02×10^{-4}
4	1.00	0.50	8.29×10^{-4}

c.ii. Determine the rate constant, k, with its units, using the data from experiment 3. [2]

c.iii. Identify the molecularity of the rate-determining step in this reaction. [1]

d.i. 2-bromobutane exists as optical isomers. [1]

State the essential feature of optical isomers.

d.ii. 2-bromobutane exists as optical isomers. [2]

Outline how a polarimeter can distinguish between these isomers.

f. Describe the formation of σ and π bonds in an alkene. [2]

g. The two most abundant isotopes of bromine have the mass numbers 79 and 81. [2]

Calculate the relative abundance of $^{79}\mathrm{Br}$ using table 5 of the data booklet, assuming the abundance of the other isotopes is negligible.

2-methylbutan-2-ol, $(\mathrm{CH_3})_2\mathrm{C(OH)CH_2CH_3}$, is a liquid with a smell of camphor that was formerly used as a sedative. One way of producing it starts with 2-methylbut-2-ene.

As well as 2-methylbutan-2-ol, the reaction also produces a small quantity of an optically active isomer, **X**.

2-methylbutan-2-ol can also be produced by the hydrolysis of 2-chloro-2-methylbutane, $(\mathrm{CH_3})_2\mathrm{CClC_2H_5}$, with aqueous sodium hydroxide.

2-chloro-2-methylbutane contains some molecules with a molar mass of approximately $106\ \mathrm{g\,mol^{-1}}$ and some with a molar mass of approximately $108\ \mathrm{g\,mol^{-1}}$.

2-

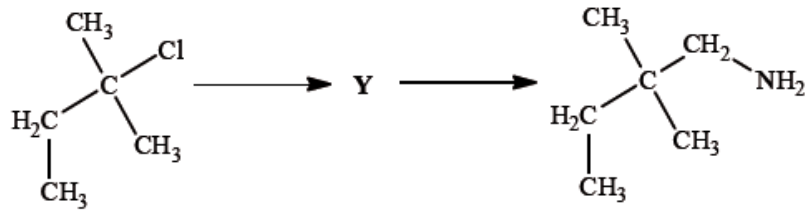

chloro-2-methylbutane can also be converted into compound **Z** by a two-stage reaction via compound **Y**:

2-chloro-2-methylbutane Z

a. State the other substances required to convert 2-methylbut-2-ene to 2-methylbutan-2-ol. [2]

b. Explain whether you would expect 2-methylbutan-2-ol to react with acidified potassium dichromate(VI). [2]

c.i. State what is meant by *optical activity*. [1]

c.ii. State what optical activity indicates about the structure of the molecule. [1]

c.iii. Optical activity can be detected using a polarimeter. Explain how this works. [3]

c.iv. Deduce the structural formula of **X**. [1]

d. Explain why 2-methylbut-2-ene is less soluble in water than 2-methylbutan-2-ol. [2]

e.i. Explain the mechanism of this reaction using curly arrows to represent the movement of electron pairs. [4]

e.ii. State the rate expression for this reaction and the units of the rate constant. [2]

e.iii. Suggest why, for some other halogenoalkanes, this hydrolysis is much more effective in alkaline rather than in neutral conditions. [1]

f.i. Outline why there are molecules with different molar masses. [1]

g.i. Draw the structure of **Y**. [1]

g.ii. State the reagent and any catalyst required for both the formation of **Y** and the conversion of **Y** into **Z**. [3]

Formation of **Y**:

Conversion of **Y** into **Z**:

There are several structural isomers with the molecular formula $C_5H_{11}Br$.

All the isomers react when warmed with a dilute aqueous solution of sodium hydroxide according to the equation below.

$$C_5H_{11}Br + NaOH \rightarrow C_5H_{11}OH + NaBr$$

a. Deduce the name of **one** of the isomers which can exist as enantiomers and draw three-dimensional representations of its **two** enantiomers. [3]

b.i. The reaction with 1-bromopentane proceeds by an S_N2 mechanism. Describe this mechanism using structural formulas and curly arrows to represent the movement of electron pairs. [3]

b.ii. The reaction with 2-bromo-2-methylbutane proceeds by an S_N1 mechanism. Describe this mechanism using structural formulas and curly arrows to represent the movement of electron pairs. [3]

b.iii. Explain why 1-bromopentane reacts by an S_N2 mechanism whereas 2-bromo-2-methylbutane reacts by an S_N1 mechanism. [3]

b.iv. Explain whether the boiling point of 1-bromopentane will be higher, lower or the same as that of 2-bromo-2-methylbutane. [3]

b.v. The product $C_5H_{11}OH$ formed from the reaction with 1-bromopentane is warmed with ethanoic acid in the presence of a few drops of concentrated sulfuric acid. State the name of the type of reaction taking place and the structural formula of the organic product. [2]

$25.0\ cm^3$ of $0.200\ mol\,dm^{-3}$ ethanoic acid was added to $30.0\ cm^3$ of a $0.150\ mol\,dm^{-3}$ sodium hydrogencarbonate solution, $NaHCO_3(aq)$.

The molar mass of a volatile organic liquid, **X**, can be determined experimentally by allowing it to vaporize completely at a controlled temperature and pressure. 0.348 g of **X** was injected into a gas syringe maintained at a temperature of 90 °C and a pressure of $1.01 \times 10^5\ Pa$. Once it had reached equilibrium, the gas volume was measured as $95.0\ cm^3$.

Bromoethane, CH_3CH_2Br, undergoes a substitution reaction to form ethylamine, $CH_3CH_2NH_2$.

Many organic compounds exist as stereoisomers.

a. Outline how electrical conductivity can be used to distinguish between a $0.200\ mol\,dm^{-3}$ solution of ethanoic acid, CH_3COOH, and a $0.200\ mol\,dm^{-3}$ solution of hydrochloric acid, HCl. [1]

b. (i) State an equation for the reaction of ethanoic acid with a solution of sodium hydrogencarbonate. [5]

(ii) Determine which is the limiting reagent. Show your working.

(iii) Calculate the mass, in g, of carbon dioxide gas produced.

c. (i) Determine the amount, in mol, of **X** in the gas syringe. [4]

(ii) Calculate the molar mass of **X**.

d.i. Deduce the mechanism for the reaction using equations and curly arrows to represent the movement of electron pairs. [3]

e. (i) Outline the meaning of the term *stereoisomers*. [6]

(ii) Draw the structures of the two stereoisomers of dichloroethene, $C_2H_2Cl_2$.

(iii) Explain why this type of stereoisomerism exists in $C_2H_2Cl_2$.

(iv) Draw the structures of the two stereoisomers of 1-chloro-1-fluoroethane, C_2H_4FCl, showing the relationship between them.

(v) Outline how the two isomers of C_2H_4FCl could be distinguished from each other.

Buta-1,3-diene can be hydrogenated to produce butane, according to the reaction below.

$$C_4H_6(g) + 2H_2(g) \rightarrow C_4H_{10}(g)$$

a. State the conditions necessary for this reaction. [2]

b. Determine the standard enthalpy change of reaction, ΔH^{Θ}, in $kJ\,mol^{-1}$, at 298 K for the hydrogenation reaction, using Table 11 of the Data Booklet. [1]

c. Calculate the standard free energy change, ΔG^{Θ}, in $kJ\,mol^{-1}$, at 298 K for the hydrogenation reaction, using Table 11 of the Data Booklet. [1]

d. (i) Determine the standard entropy change of the reaction, ΔS^{Θ}, at 298 K, in $kJ\,K^{-1}mol^{-1}$, using your answers from (b) and (c). [8]

(ii) Explain why the standard entropy change for the hydrogenation of buta-1,3-diene has a negative sign.

(iii) Predict whether the hydrogenation reaction becomes more or less spontaneous as the temperature increases.

(iv) Determine the temperature, in K, at which the spontaneity changes.

(v) Determine the standard entropy, S^{Θ}, for hydrogen in $\mathrm{J\,K^{-1}mol^{-1}}$, using Table 11 of the Data Booklet and your answer for (d)(i).

The photochemical chlorination of methane can occur at low temperature.

The overall equation for monochlorination of methane is:

$$CH_4(g) + Cl_2(g) \rightarrow CH_3Cl(g) + HCl(g)$$

Calculate the standard enthalpy change for the reaction, ΔH^{θ}, using section 12 of the data booklet.

This question is about ethene, C_2H_4, and ethyne, C_2H_2.

a.i. Ethyne, like ethene, undergoes hydrogenation to form ethane. State the conditions required. [2]

a.ii. Outline the formation of polyethene from ethene by drawing three repeating units of the polymer. [1]

b. Ethyne reacts with chlorine in a similar way to ethene. Formulate equations for the following reactions. [2]

One mole of ethyne reacts with one mole of chlorine:

. . . . . .

. . . . . .

One mole of benzene reacts with one mole of chlorine:

. . . . . .

. . . . . .

c.i. Under certain conditions, ethyne can be converted to benzene. [2]

Determine the standard enthalpy change, $\Delta H^{\ominus}$, for the reaction stated, using section 11 of the data booklet.

$$3C_2H_2(g) \rightarrow C_6H_6(g)$$

c.ii. Determine the standard enthalpy change, $\Delta H^{\ominus}$, for the following similar reaction, using ΔH_f values in section 12 of the data booklet. [2]

$$3C_2H_2(g) \rightarrow C_6H_6(l)$$

c.iii. Explain, giving two reasons, the difference in the values for (c)(i) and (ii). If you did not obtain answers, use −475 kJ for (i) and −600 kJ for (ii). [2]

c.iv. Calculate the standard entropy change, $\Delta S^{\ominus}$, in J K^{-1}, for the reaction in (ii) using section 12 of the data booklet. [1]

c.v. Determine, showing your working, the spontaneity of the reaction in (ii) at 25 °C. [3]

d.

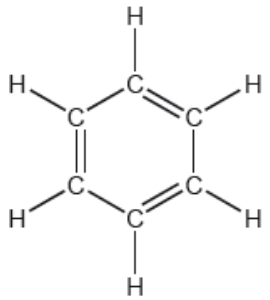

One possible Lewis structure for benzene is shown. [1]

State one piece of physical evidence that this structure is **incorrect**.

Benzene is an aromatic hydrocarbon.

a. Discuss the physical evidence for the structure of benzene. [2]

b. State the typical reactions that benzene and cyclohexene undergo with bromine. [1]

Benzene:

. . . . . .

Cyclohexene:

. . . . . .

c. State the reagents used to convert benzene to nitrobenzene and the formula of the electrophile formed. [2]

d. Explain the mechanism for the nitration of benzene, using curly arrows to show the movement of electron pairs. [4]

e. State the reagents used in the two-stage conversion of nitrobenzene to aniline. [2]

This question is about the reactions of halogenoalkanes.

a. Compare and contrast the mechanisms by which 1-chlorobutane, $CH_3CH_2CH_2CH_2Cl$, and 2-chloro-2-methylpropane, $(CH_3)_3CCl$, react with aqueous sodium hydroxide, giving **two** similarities and **one** difference. [3]

Two similarities:

. . . . . .

. . . . . .

. . . . . .

. . . . . .

One difference:

. . . . . .

. . . . . .

. . . . . .

b. Outline why the rate of reaction of the similar bromo-compounds is faster. [1]

c.i. State the organic product of the reaction between 1-chlorobutane, $CH_3CH_2CH_2CH_2Cl$, and aqueous sodium hydroxide. [1]

c.ii. Suggest how this product could be synthesized in one step from butanoic acid. [1]

c.iii. Deduce the name of the class of compound formed when the product of (c)(i) reacts with butanoic acid. [1]

Organic compounds often have isomers.

A straight chain molecule of formula $C_5H_{10}O$ contains a carbonyl group. The compound cannot be oxidized by acidified potassium dichromate(VI) solution.

A tertiary halogenoalkane with three different alkyl groups, $(R_1R_2R_3)C–X$, undergoes a S_N1 reaction and forms two isomers.

a.i. Deduce the structural formulas of the two possible isomers. [2]

a.

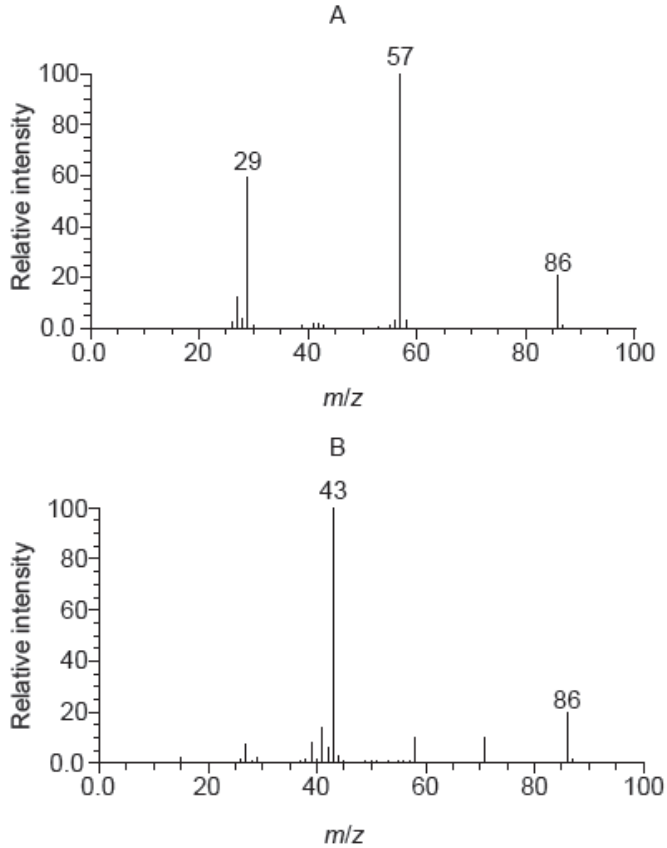

ii. Mass spectra **A** and **B** of the two isomers are given. [2]

[Source: NIST Mass Spec Data Center, S.E. Stein, director, "Mass Spectra" in *NIST Chemistry WebBook*, NIST Standard Reference Database Number 69, Eds. P.J. Linstrom and W.G. Mallard, National Institute of Standards and Technology, Gaithersburg MD, 20899, doi:10.18434/T4D303, (retrieved May 31, 2018).]

Explain which spectrum is produced by each compound using section 28 of the data booklet.

A:

.....

.....

B:

.....

.....

b.i. State the type of bond fission that takes place in a S_N1 reaction. [1]

b.ii. State the type of solvent most suitable for the reaction. [1]

b.iii Draw the structure of the intermediate formed stating its shape. [2]

Shape:

. . . . . .

b.iv Suggest, giving a reason, the percentage of each isomer from the S_N1 reaction. [2]

c. Nitrobenzene, $C_6H_5NO_2$, can be converted to phenylamine via a two-stage reaction. [2]

In the first stage, nitrobenzene is reduced with tin in an acidic solution to form an intermediate ion and tin(II) ions. In the second stage, the intermediate ion is converted to phenylamine in the presence of hydroxide ions.

Formulate the equation for each stage of the reaction.

Stage one:

. . . . . .

. . . . . .

Stage two:

. . . . . .

. . . . . .

The Bombardier beetle sprays a mixture of hydroquinone and hydrogen peroxide to fight off predators. The reaction equation to produce the spray can be written as:

$$\underset{\text{hydroquinone}}{C_6H_4(OH)_2(aq)} + H_2O_2(aq) \rightarrow \underset{\text{quinone}}{C_6H_4O_2(aq)} + 2H_2O(l)$$

b.i. Hydrogenation of propene produces propane. Calculate the standard entropy change, ΔS^{θ}, for the hydrogenation of propene. [2]

Formula	$S^{\ominus}$ / $J\,K^{-1}\,mol^{-1}$
$H_2(g)$	+131
$C_3H_6(g)$	+267
$C_3H_8(g)$	+270

b.ii. The standard enthalpy change, ΔH^{θ}, for the hydrogenation of propene is –124.4 kJ mol^{-1}. Predict the temperature above which the hydrogenation reaction is not spontaneous. [2]

This question is about carbon and chlorine compounds.

a. Ethane, C_2H_6, reacts with chlorine in sunlight. State the type of this reaction and the name of the mechanism by which it occurs. [1]

Type of reaction:

. . . . . .

Mechanism:

. . . . . .

b.i. Formulate equations for the two propagation steps and one termination step in the formation of chloroethane from ethane. [3]

Two propagation steps:

. . . . . .

. . . . . .

. . . . . .

. . . . . .

One termination step:

. . . . . .

. . . . . .

b.ii. Deduce the splitting patterns in the ^1H NMR spectrum of C_2H_5Cl. [1]

b.iii. Explain why tetramethylsilane (TMS) is often used as a reference standard in ^1H NMR. [2]

c.i. One possible product, **X**, of the reaction of ethane with chlorine has the following composition by mass: [2]

carbon: 24.27%, hydrogen: 4.08%, chlorine: 71.65%

Determine the empirical formula of the product.

c.

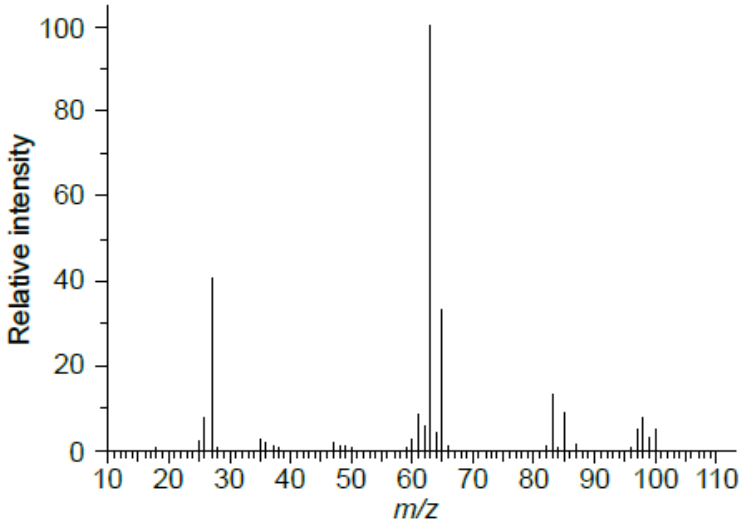

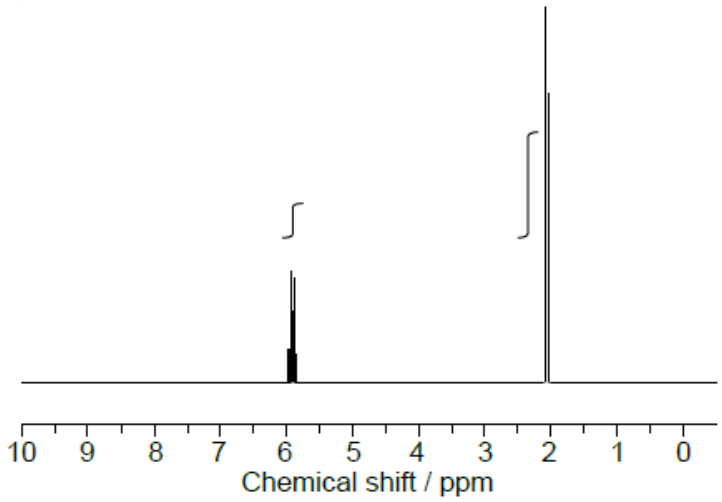

ii. The mass and ^1H NMR spectra of product **X** are shown below. Deduce, giving your reasons, its structural formula and hence the name of the compound. [3]

Mass spectrum:

^1H NMR spectrum:

[Source: http://sdbs.db.aist.go.jp]

c.iii When the product **X** is reacted with NaOH in a hot alcoholic solution, C_2H_3Cl is formed. State the role of the reactant NaOH other than as a nucleophile. [1]

d. Chloroethene, C_2H_3Cl, can undergo polymerization. Draw a section of the polymer with three repeating units. [1]

Compound **A** and compound **B** are hydrocarbons.

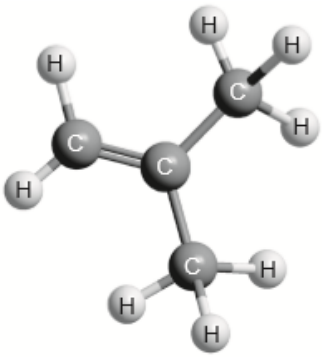

A

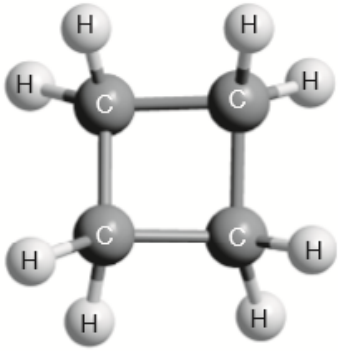

B

a. (i) State the term that is used to describe molecules that are related to each other in the same way as compound **A** and compound **B**. [3]

(ii) Suggest a chemical test to distinguish between compound **A** and compound **B**, giving the observation you would expect for each.

Test:

Observation with **A**:

Observation with **B**:

b. Outline how you could use the IR spectra of compounds **A** and **B** and section 26 of the data booklet to identify them. [1]

c. Two signals occur in the ^{1}H NMR spectrum of compound **A**. Deduce their expected chemical shift and their splitting pattern, using section 27 of the data booklet. [2]

Signal	1	2
Chemical shift / ppm	.....	.....
Splitting pattern	.....	.....

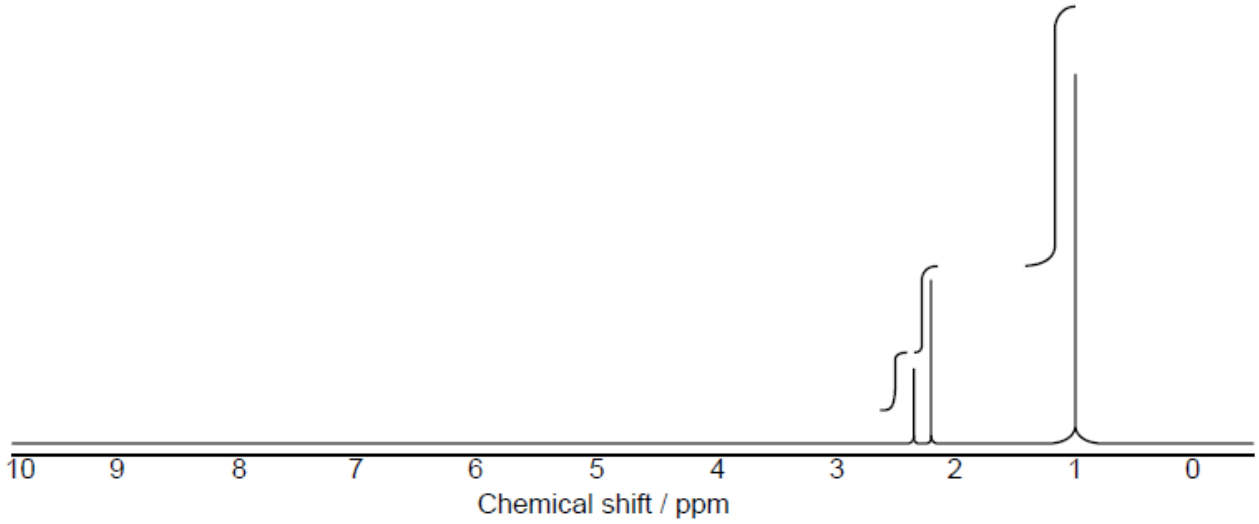

A compound with a molecular formula $C_7H_{14}O$ produced the following high resolution ^{1}H NMR spectrum.

a.i. Deduce what information can be obtained from the ^{1}H NMR spectrum. [3]

Number of hydrogen environments:

. . . . . .

Ratio of hydrogen environments:

. . . . . .

Splitting patterns:

. . . . . .

a.ii. Identify the functional group that shows stretching at 1710 cm^{-1} in the infrared spectrum of this compound using section 26 of the data booklet and the ^{1}H NMR. [1]

a.iii. Suggest the structural formula of this compound. [2]

b.i. Bromine was added to hexane, hex-1-ene and benzene. Identify the compound(s) which will react with bromine in a well-lit laboratory. [1]

b.ii. Deduce the structural formula of the main organic product when hex-1-ene reacts with hydrogen bromide. [1]

c.i. State the reagents and the name of the mechanism for the nitration of benzene. [2]

Reagents:

. . . . . .

Name of mechanism:

. . . . . .

c.ii. Outline, in terms of the bonding present, why the reaction conditions of halogenation are different for alkanes and benzene. [1]

d. Below are two isomers, A and B, with the molecular formula C_4H_9Br. [3]

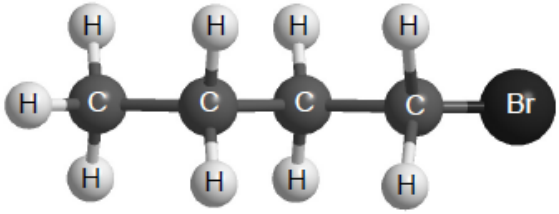

A

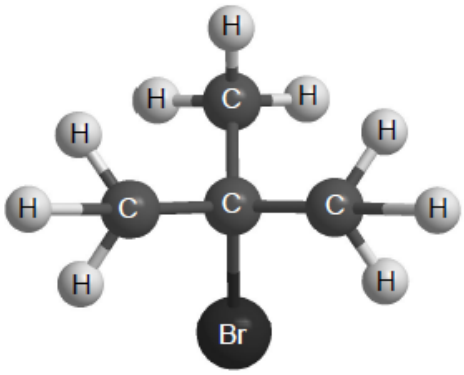

B

Explain the mechanism of the nucleophilic substitution reaction with NaOH(aq) for the isomer that reacts almost exclusively by an S_N2 mechanism using curly arrows to represent the movement of electron pairs.

Phosgene, $COCl_2$, is usually produced by the reaction between carbon monoxide and chlorine according to the equation:

$$CO(g) + Cl_2(g) \rightleftharpoons COCl_2(g)$$

a. (i) Deduce the equilibrium constant expression, K_c, for this reaction. [8]

(ii) At exactly 600°C the value of the equilibrium constant is 0.200. Calculate the standard Gibbs free energy change, $\Delta G^{\ominus}$, for the reaction, in kJ, using sections 1 and 2 of the data booklet. State your answer to **three** significant figures.

(iii) The standard enthalpy change of formation of phosgene, $\Delta H_f^{\ominus}$, is –220.1kJmol^{-1}. Determine the standard enthalpy change, $\Delta H^{\ominus}$, for the forward reaction of the equilibrium, in kJ, using section 12 of the data booklet.

(iv) Calculate the standard entropy change, $\Delta S^{\ominus}$, in JK^{-1}, for the forward reaction at 25°C, using your answers to (a) (ii) and (a) (iii). (If you did not obtain an answer to (a) (ii) and/or (a) (iii) use values of +20.0 kJ and –120.0 kJ respectively, although these are not the correct answers.)

b.

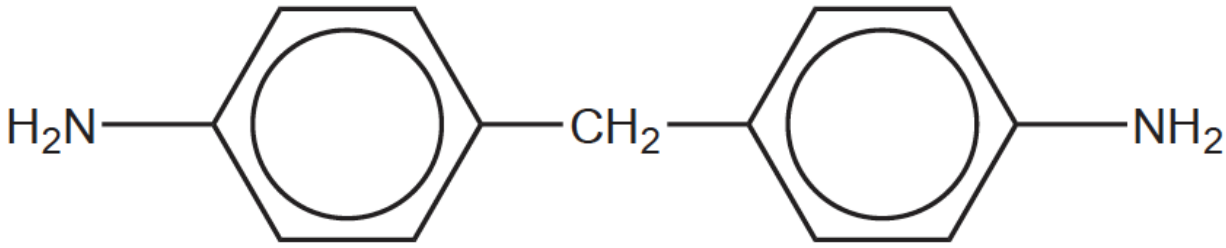

One important industrial use of phosgene is the production of polyurethanes. Phosgene is reacted with diamine **X**, derived from phenylamine. [8]

X

(i) Classify diamine **X** as a primary, secondary or tertiary amine.

(ii) Phenylamine, $C_6H_5NH_2$, is produced by the reduction of nitrobenzene, $C_6H_5NO_2$. Suggest how this conversion can be carried out.

(iii) Nitrobenzene can be obtained by nitrating benzene using a mixture of concentrated nitric and sulfuric acids. Formulate the equation for the equilibrium established when these two acids are mixed.

(iv) Deduce the mechanism for the nitration of benzene, using curly arrows to indicate the movement of electron pairs.

c.

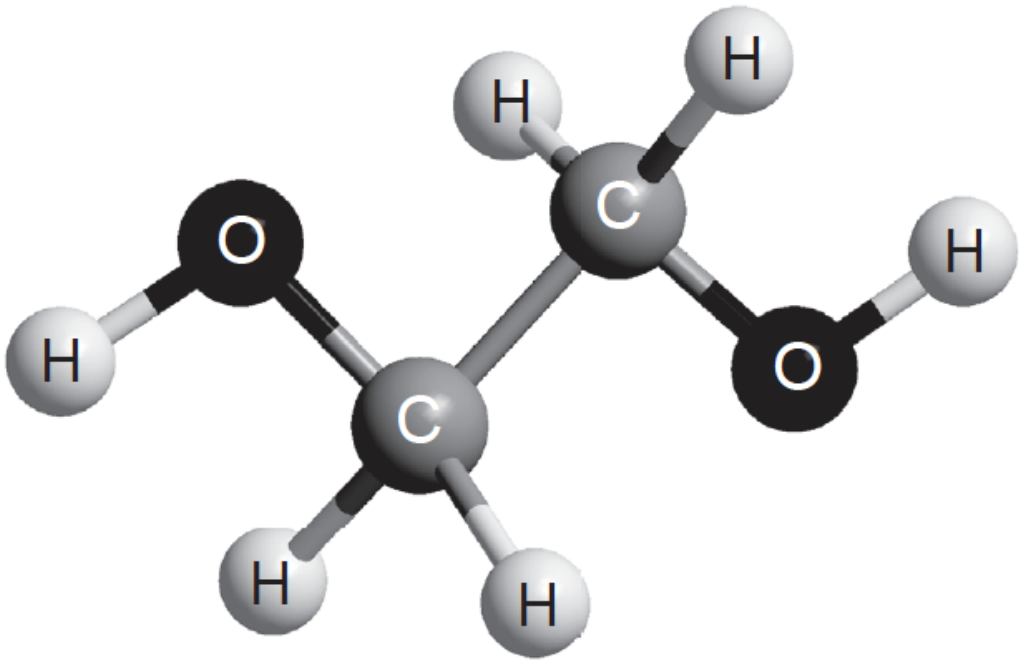

The other monomer used in the production of polyurethane is compound **Z** shown below. [5]

(i) State the name, applying IUPAC rules, of compound **Z** and the class of compounds to which it belongs.

Name:

Class:

(ii) Deduce the number of signals you would expect to find in the ^{1}H NMR spectrum of compound **Z**, giving your reasons.

The mass spectrum and infrared (IR) spectrum of compound **Z** are shown below:

Mass spectrum

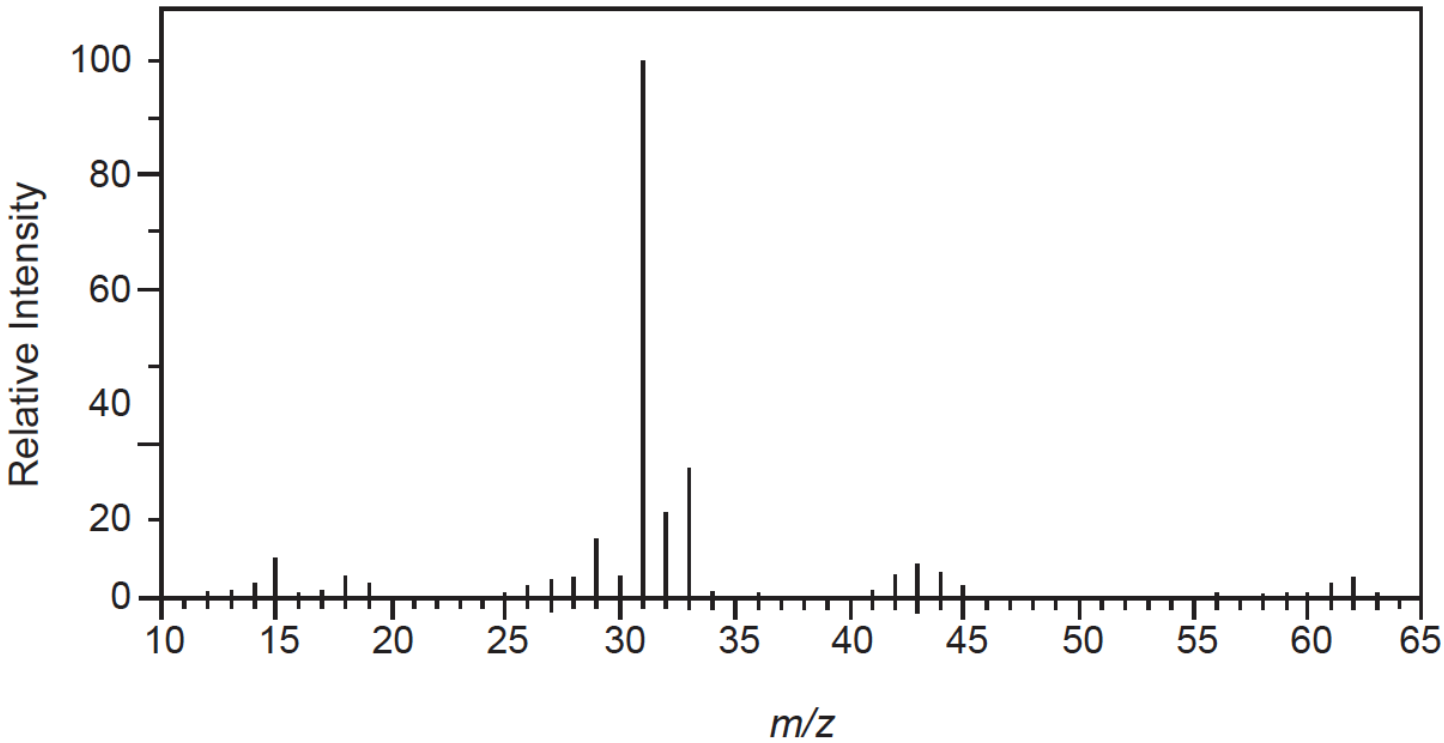

[Source: http://sdbs.db.aist.go.jp]

IR spectrum

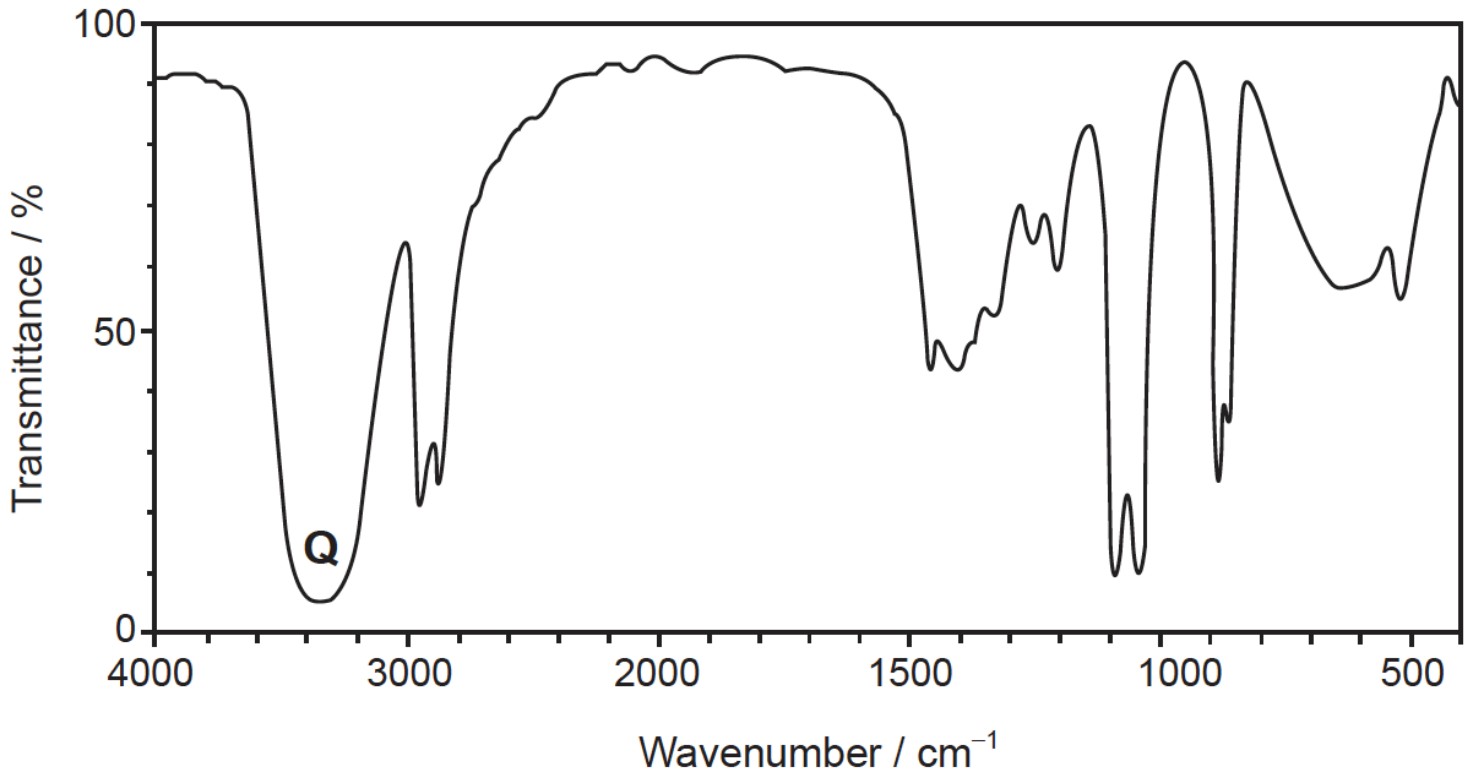

[Source: http://sdbs.db.aist.go.jp]

(iii) Identify the species causing the large peak at *m/z*=31 in the mass spectrum.

(iv) Identify the bond that produces the peak labelled **Q** on the IR spectrum, using section 26 of the data booklet.

d. Phenylamine can act as a weak base. Calculate the pH of a 0.0100 mol dm^{-3} solution of phenylamine at 298K using section 21 of the data booklet. [4]